Minibeast Subtraction

Write the answers in the circles. Then write the number sentence on the line below.

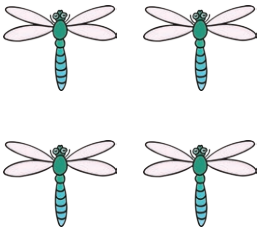

– 1 =

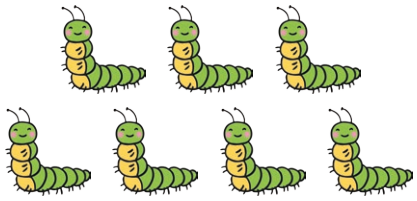

– 3 =

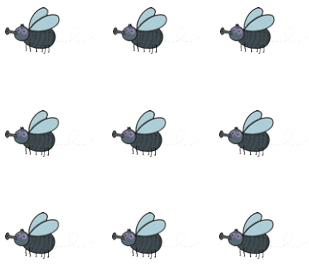

– 2 =

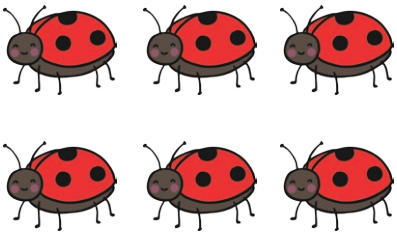

– 5 =

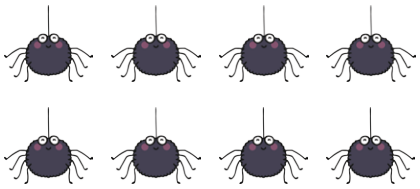

– 4 =

Minibeast Subtraction
Answers

1. 4 – 1 = 3

2. 7 – 3 = 4

3. 9 – 2 = 7

4. 6 – 5 = 1

5. 8 – 4 = 4

Minibeast Subtraction

Write the answers in the circles. Then write the number sentence on the line below.

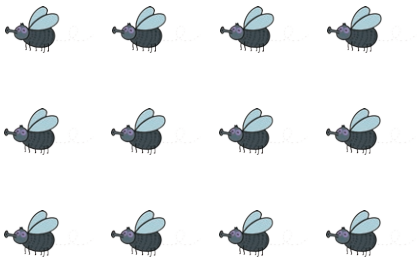

– 6 =

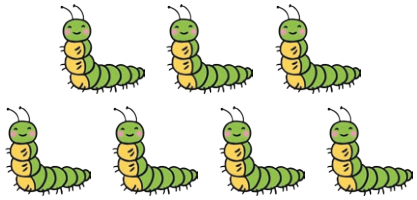

– 4 =

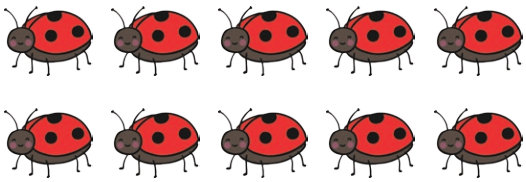

– 8 =

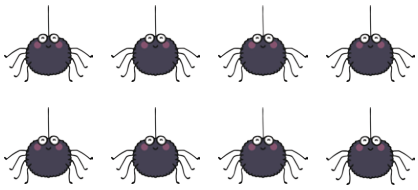

– 5 =

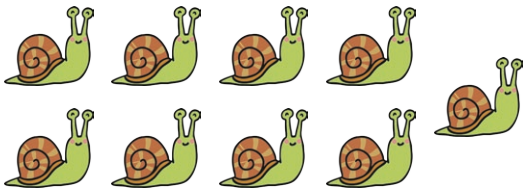

– 2 =

Minibeast Subtraction
Answers

1. **12 − 6 = 6**

2. **7 − 4 = 3**

3. **10 − 8 = 2**

4. **8 − 5 = 3**

5. **9 − 2 = 7**

Minibeast Subtraction

Write the answers in the circles. Then write the number sentence on the line below.

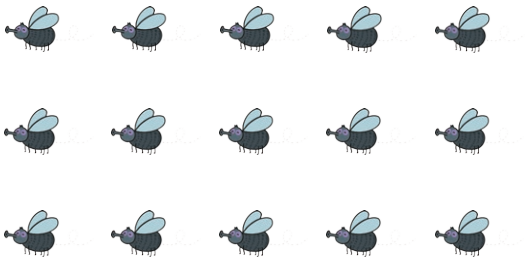

_____

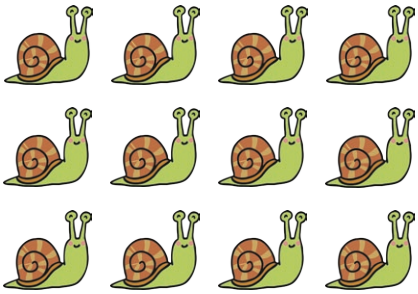

_____

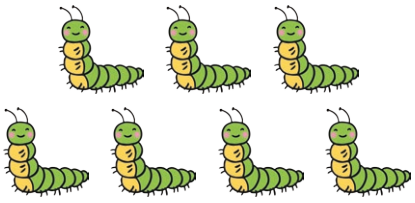

_____

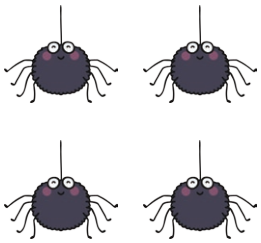

_____

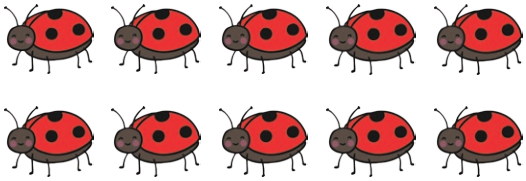

_____

Minibeast Subtraction
Answers

1. **Answer may vary**

2. **Answer may vary**

3. **Answer may vary**

4. **Answer may vary**

5. **Answer may vary**