Compare mass

1 Use the words **heavier** or **lighter** to complete the sentences.

a)

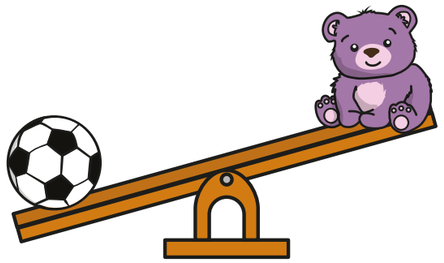

The ball is _____ than the teddy.

b)

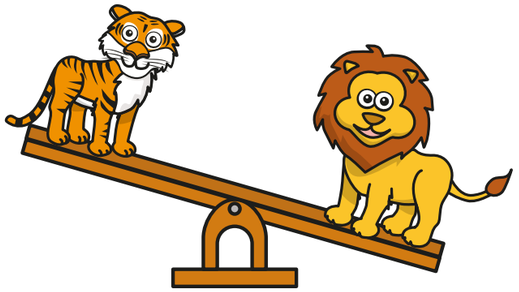

The tiger is _____ than the lion.

c)

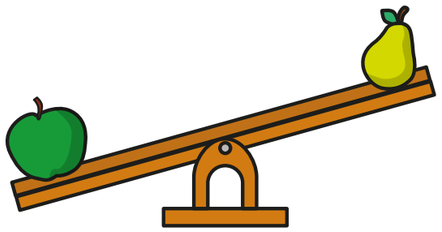

The pear is _____ than the apple.

The apple is _____ than the pear.

2 Tick the heavier object on each scale.

a)

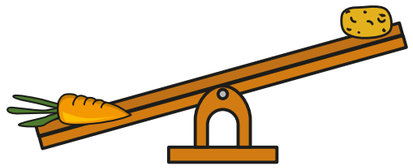

b)

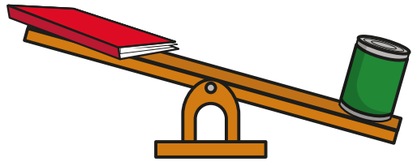

3 What is the mass of each object?

a)

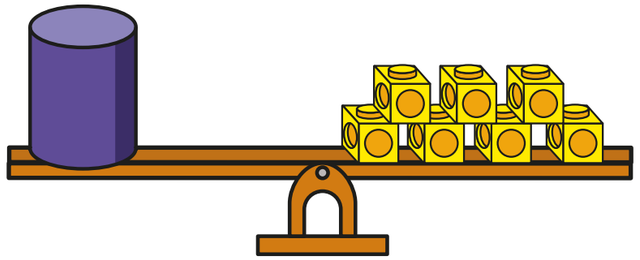

☐ cubes

b)

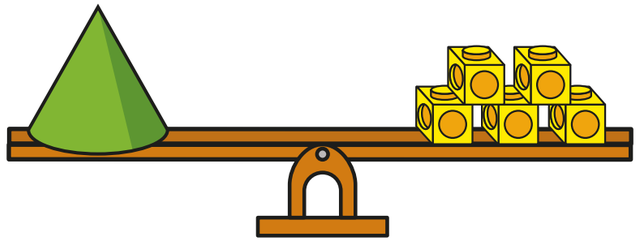

☐ cubes

c) Which object is heavier? _____

© White Rose Maths 2022

4 Which object is heavier?

Tick your answer.

a)

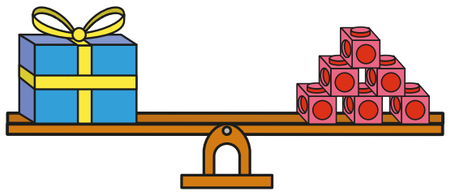

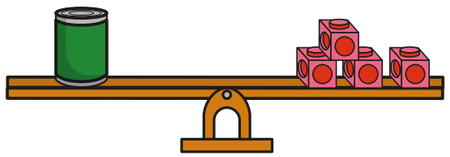

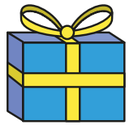

or

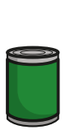

b)

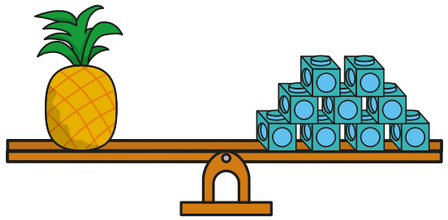

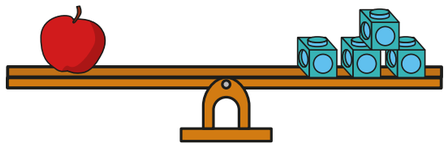

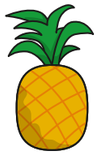

or

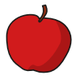

5

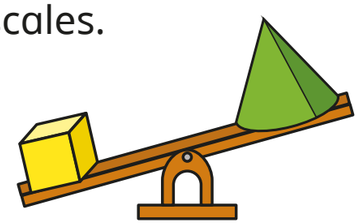

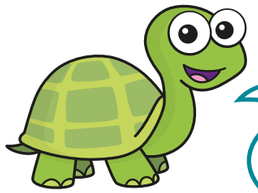

Tiny puts two objects on the scales.

The cube is lighter, because it is smaller.

What mistake has Tiny made?

6

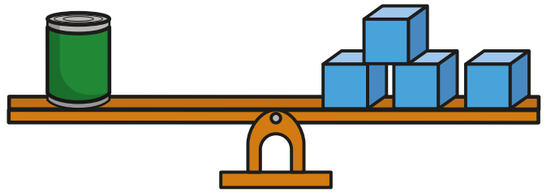

Max balances a tin with some blocks.

a) Complete the sentence.

1 tin has the same mass as ☐ blocks.

b)

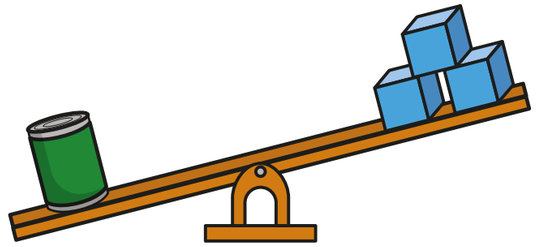

Explain why these scales do not balance.

7 Which is lighter, a sphere or a cube?

Tick your answer.

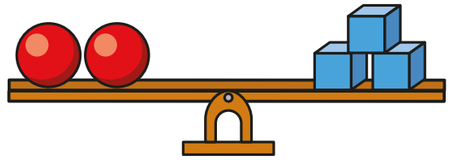

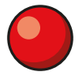

or

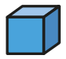

Talk about your answer with a partner.

© White Rose Maths 2022