# Tell the time to the hour

**1**

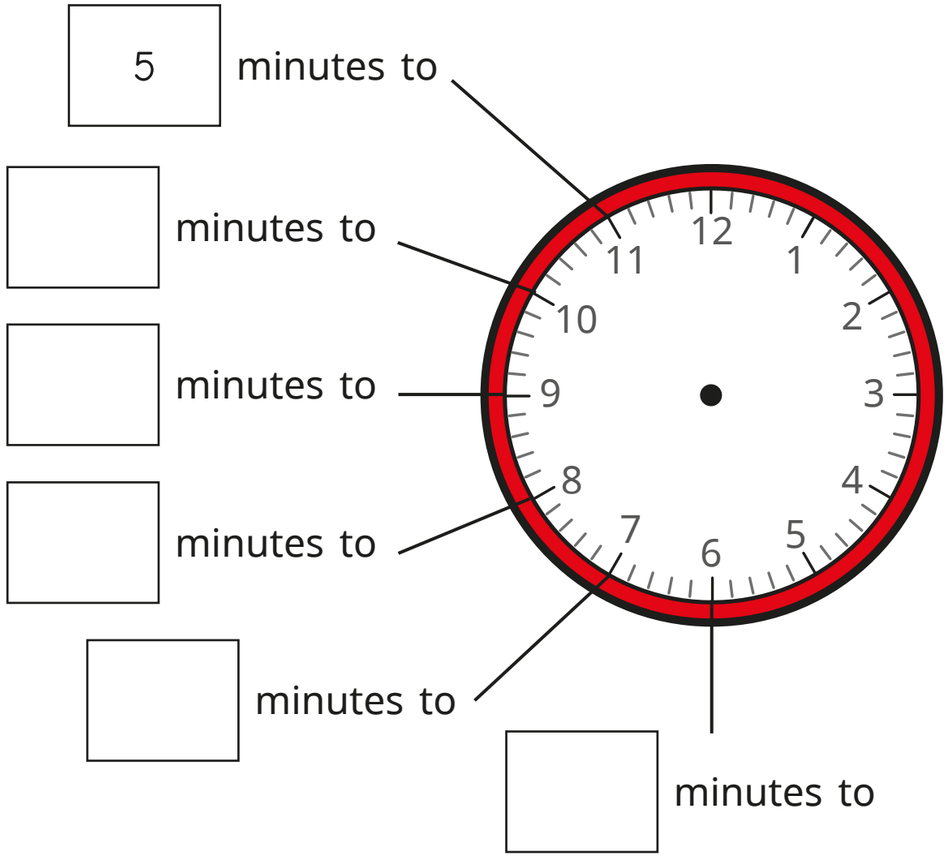

**a)** What time will it be when the minute hand is pointing to each number?

The first one has been done for you.

**b)** What is another way of saying "15 minutes to"?

_____

**2** Match the clocks to the times.

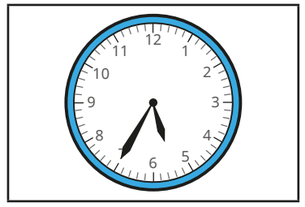

25 minutes to 5

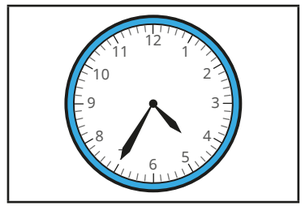

5 minutes to 5

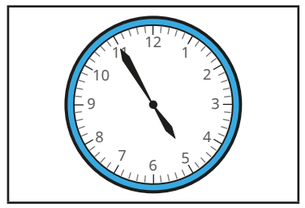

25 minutes to 6

**3** Write the times shown on the clocks.

**a)**

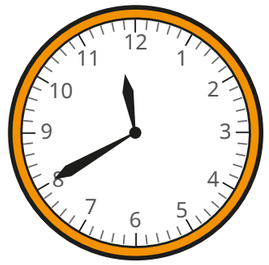

_____ minutes to 12

**b)**

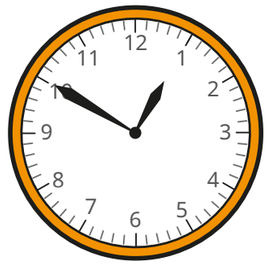

_____ minutes to 1

© White Rose Maths 2022

**c)**

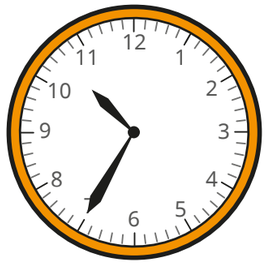

☐ minutes to ☐

**d)**

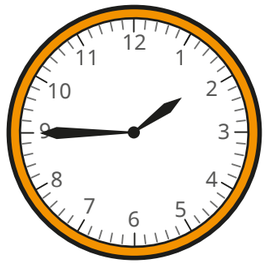

☐ minutes to ☐

**4** Draw hands on the clocks to show the times.
Some have been started for you.

**a)**

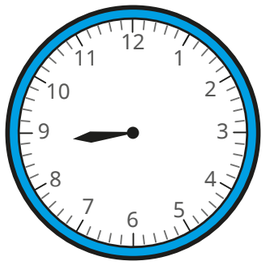

10 minutes to 9

**c)**

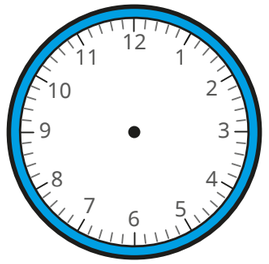

5 minutes to 1

**b)**

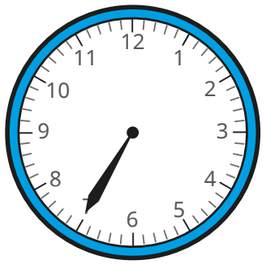

25 minutes to 12

**d)**

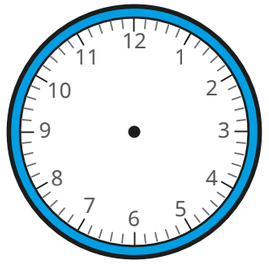

20 minutes to 8

**5**

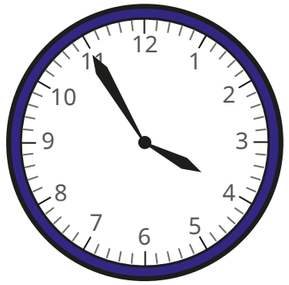

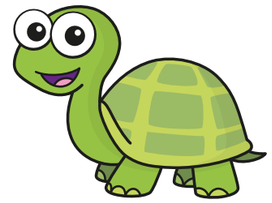

Tiny is telling the time.

The time is
11 minutes to 4

**a)** What mistake has Tiny made?

**b)** What is the correct time?

_____

**6**

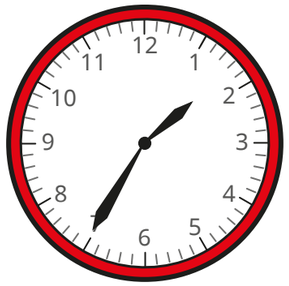

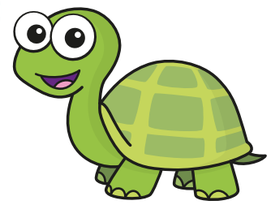

Tiny is telling the time.

The time is
35 minutes past 1

How can Tiny improve this answer?

_____

_____

© White Rose Maths 2022