Recognise tens and ones

1

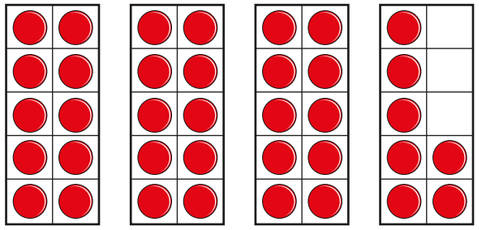

Complete the sentences to describe the counters.

There are ☐ tens and ☐ ones.

The number is ☐

2

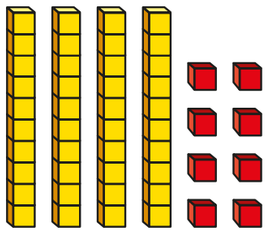

Complete the sentences to describe the base 10

There are ☐ tens and ☐ ones.

The number is ☐

3 How many crayons are there?

a)

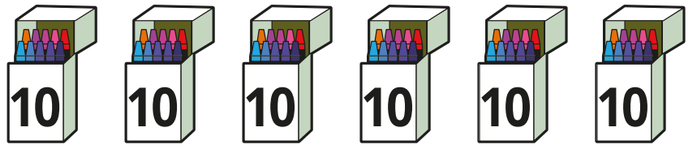

☐

b)

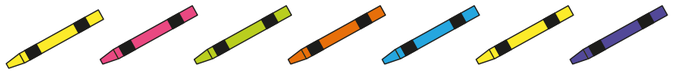

☐

c)

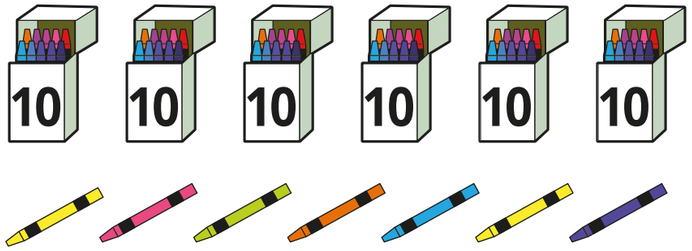

☐

4

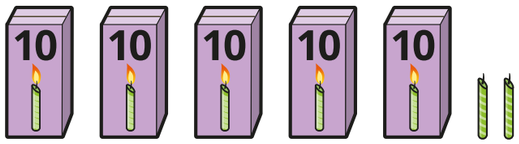

How many candles are there?

☐

How did you count them?

© White Rose Maths 2022

5

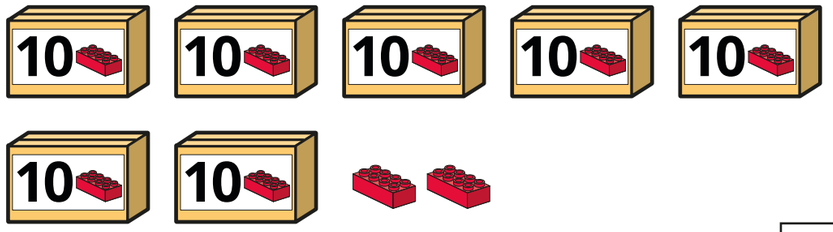

How many bricks are there?

6

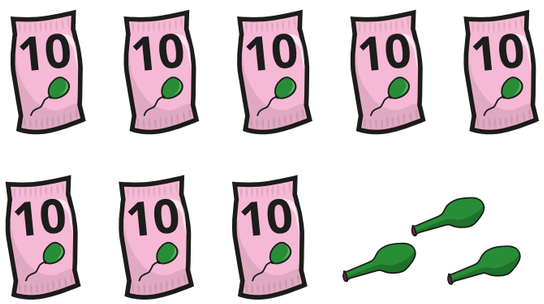

How many balloons are there?

7

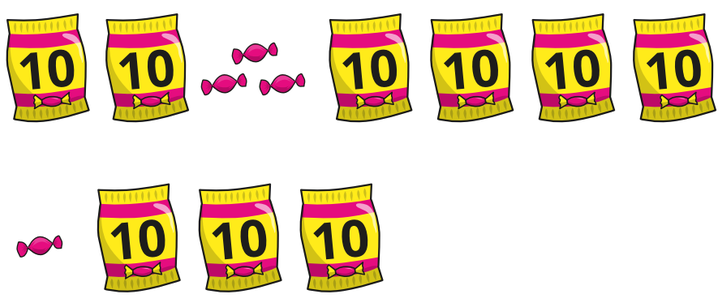

How many sweets are there?

How did you count them?

8

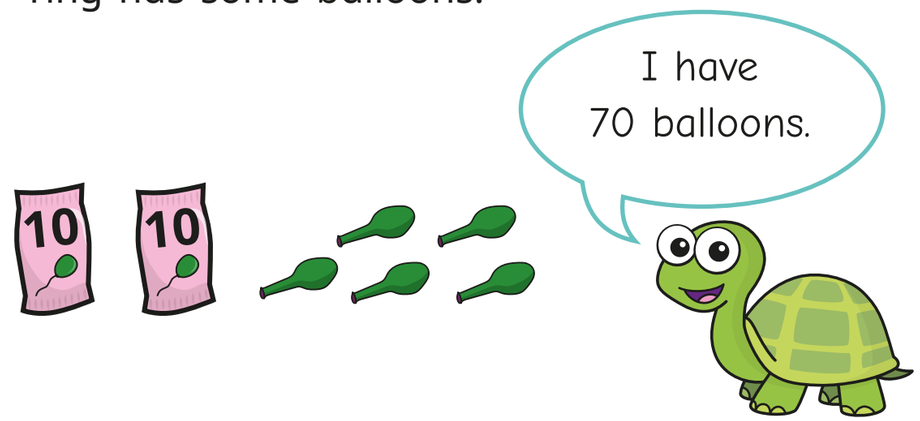

Tiny has some balloons.

Do you agree with Tiny? _____

Talk about it with a partner.

9

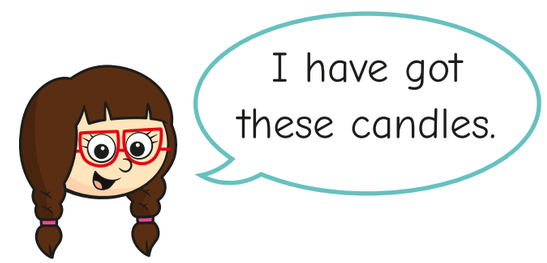

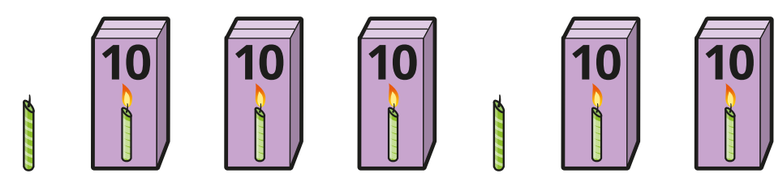

Jo needs 72 candles.

How many more candles does Jo need?

© White Rose Maths 2022