Compare lengths and heights

White Rose MATHS

1 **a)** What is the length of each object?

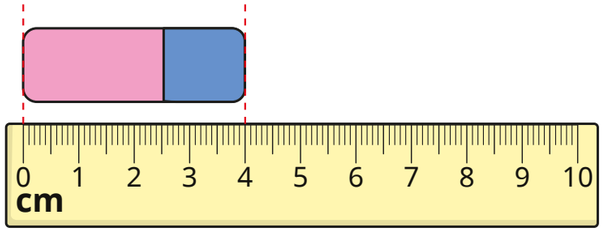

☐ cm

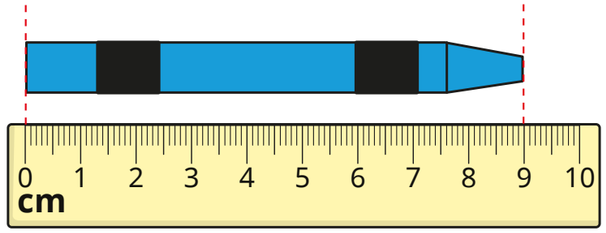

☐ cm

b) Choose a word to complete the sentences.

shorter longer

The rubber is _____ than the crayon.

The crayon is _____ than the rubber.

2

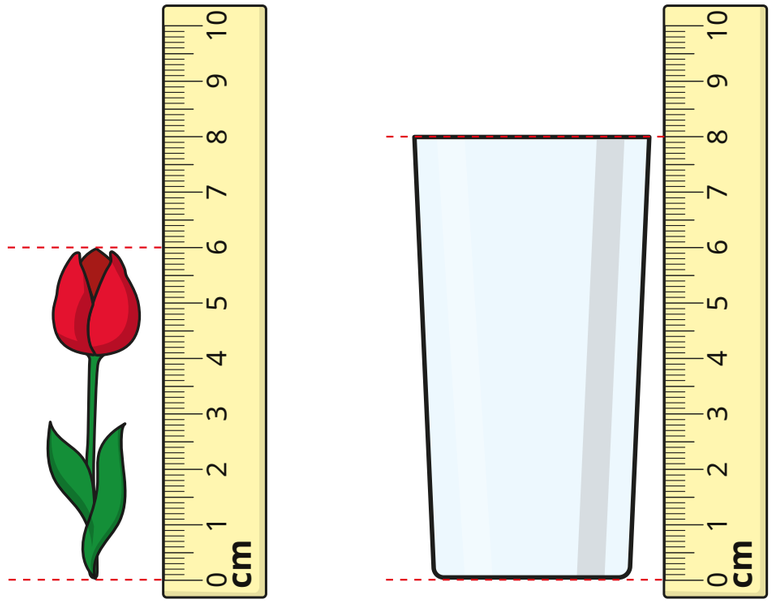

Choose a word to complete the sentence.

shorter taller

The flower is _____ than the glass.

3

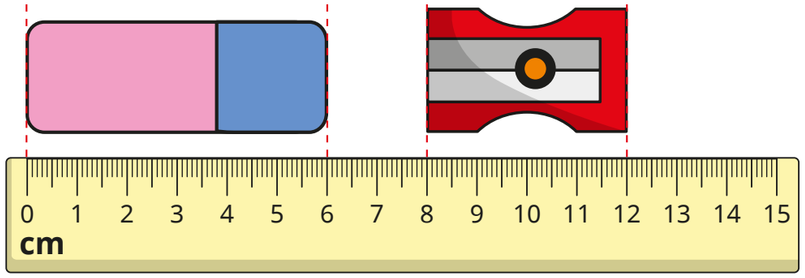

Choose a word to complete the sentence.

shorter longer

The rubber is _____ than the sharpener.

© White Rose Education 2022

4 Write <, > or = to compare the measurements.

a) 9 cm ◯ 23 cm

b) fifty metres ◯ 50 m

c) 5 m ◯ fifteen metres

d) 87 cm ◯ 83 cm

e) one metre ◯ 1 cm

5 Complete the statements.

a) ☐ cm < 41 cm

b) 14 m < ☐ m

c) 14 cm > ☐ cm

d) 12 m < ☐ m < 20 m

Is there more than one answer for each?

6

5 m = 5 cm

Why is the statement wrong?

Talk about it with a partner.

7 Here is Jo's pencil.

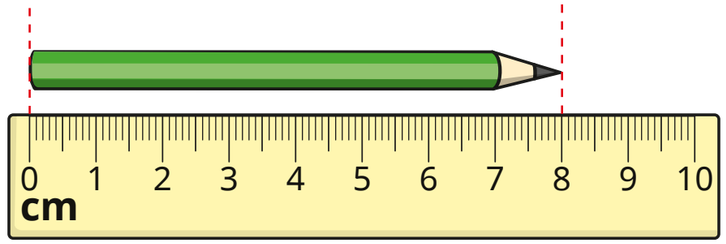

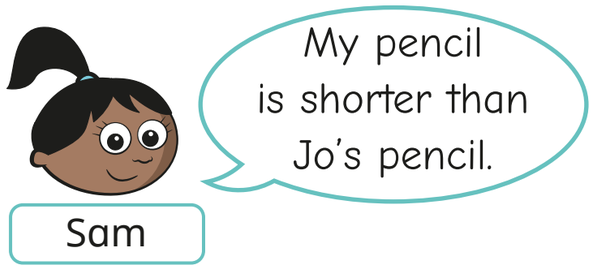

Draw Sam's pencil.

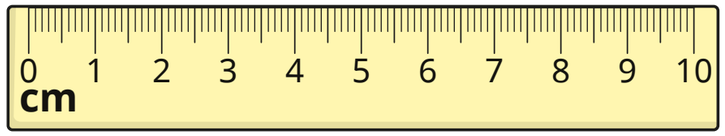

Compare answers with a partner.

© White Rose Education 2022