Make a pound

White Rose MATHS

1 How much money is there?

a)

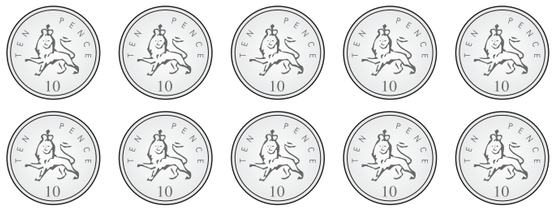

[ ] p

b)

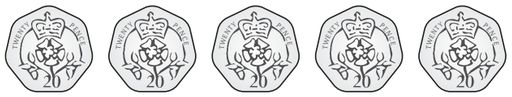

[ ] p

What do you notice?

2 Complete the additions.

a) 80p + [ ] p = 100p

b) 30p + [ ] p = 100p

c) [ ] p + 40p = £1

d) £1 = [ ] p + 50p

3 Complete the sentences.

a) [ ] pence is equal to £1

b) There are [ ] 10p coins in £1

c) There are [ ] 20p coins in £1

d) There are [ ] 50p coins in £1

4

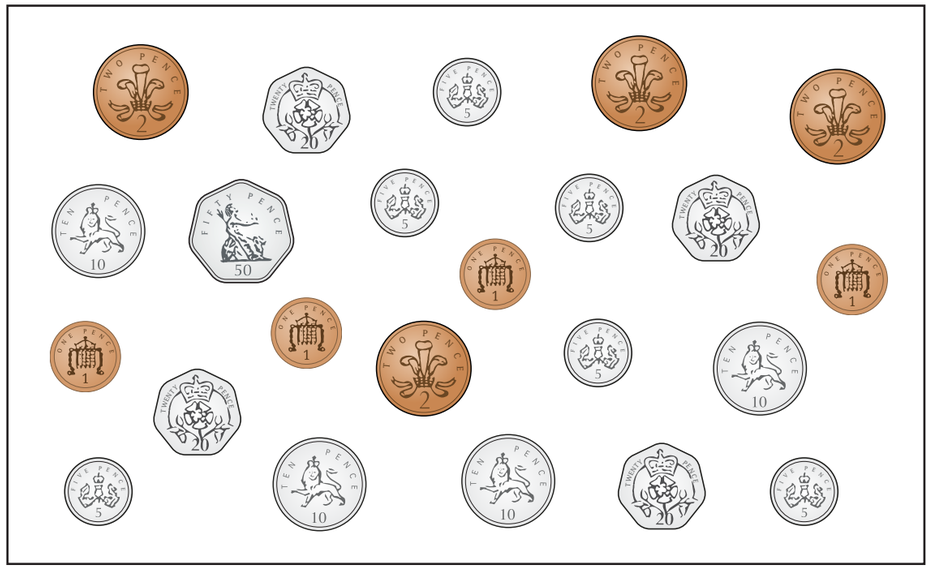

Circle coins to make £1

Are there any other ways you can do it?

Compare answers with a partner.

© White Rose Education 2022

5 Draw coins so that each purse has £1

a)

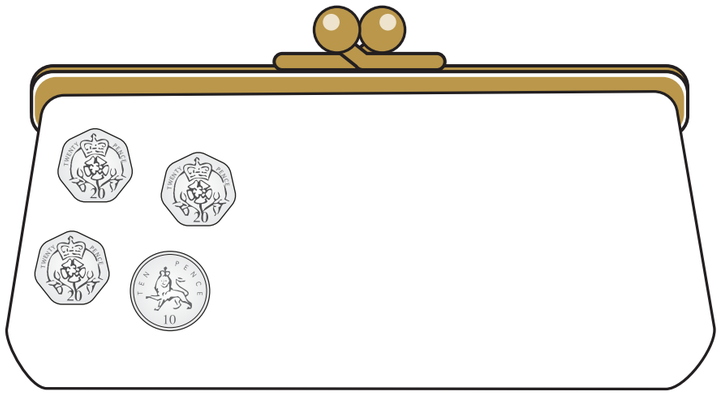

b)

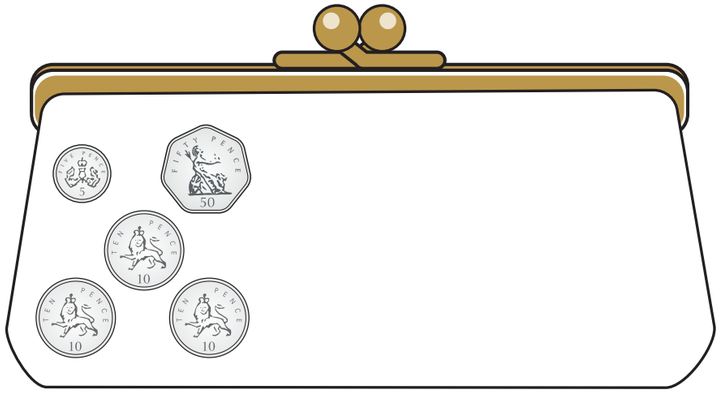

c)

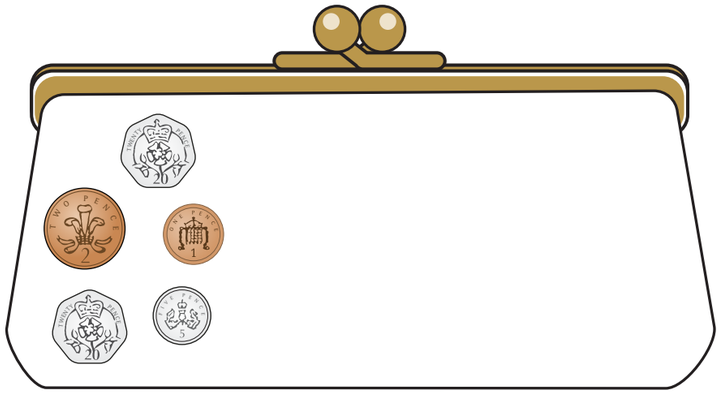

Compare answers with a partner.

6

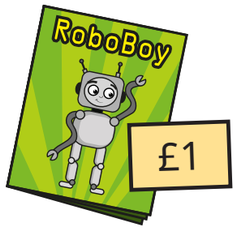

Ben and Jo want to buy a comic book each.
The comic book costs £1

a)

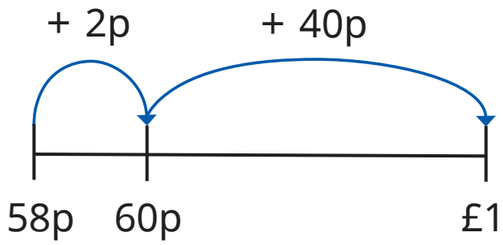

Ben has 58p

How much more money does he need?

Use the number line to help you.

p

b)

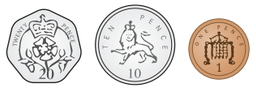

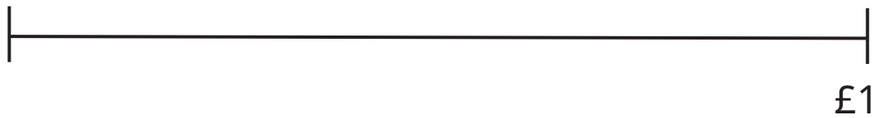

Jo has this money.

How much more money does Jo need?

Use the number line to help you.

p

© White Rose Education 2022