Compare objects

White Rose MATHS

1 Which picture shows more? Circle your answers.

a)

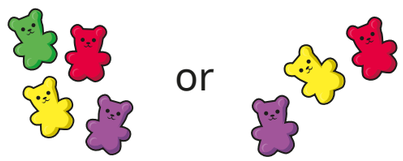

or

b)

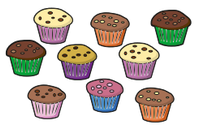

or

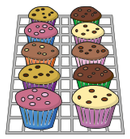

c)

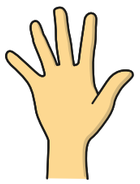

or

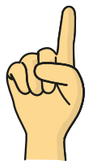

d)

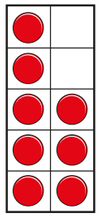

or

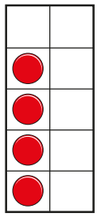

e)

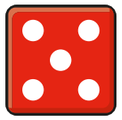

or

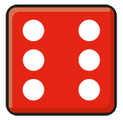

f)

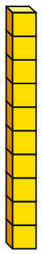

or

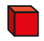

Talk about your answers with a partner.

2 Draw pictures to match the sentences.

a) 16 is greater than 12

b) 11 is less than 21

c) 18 is less than 1 ten and 9 ones.

© White Rose Education 2022

3 Write <, > or = to compare the objects.

a)

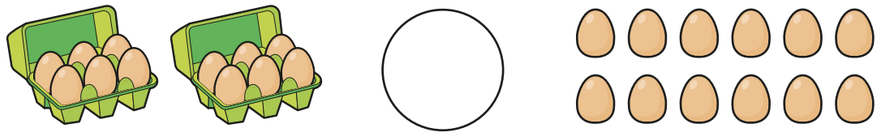

b)

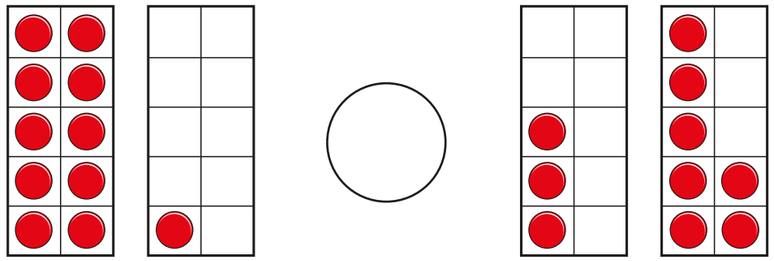

c)

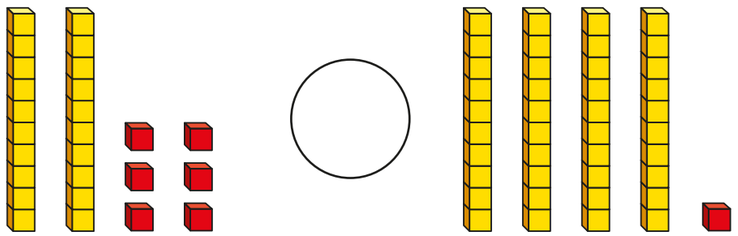

d)

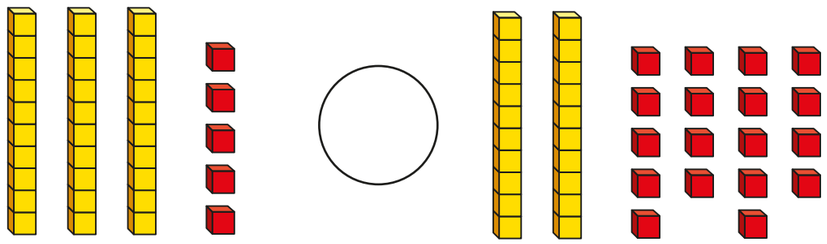

4 There are 10 cookies in each tin.

Ron has these cookies.

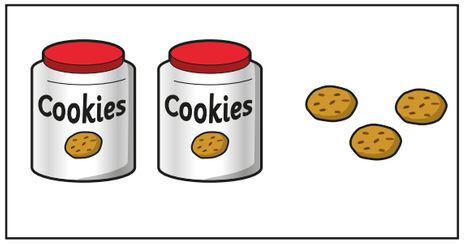

Jo has these cookies.

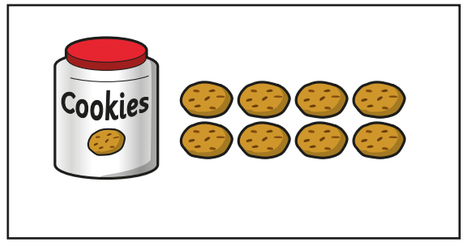

Who has fewer cookies?

_____ has fewer cookies than _____

How do you know?

5 Mo and Kim have each made a number.

Mo's number

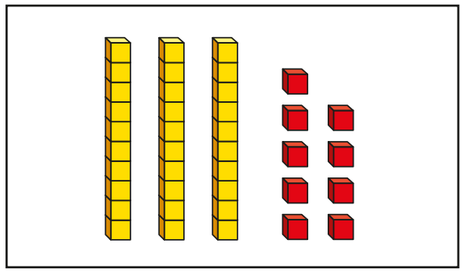

Kim's number

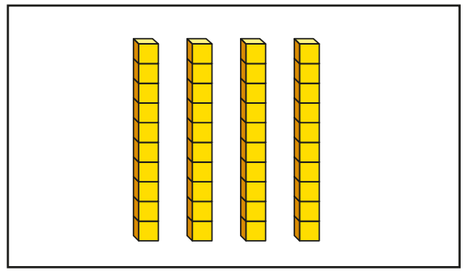

Mo thinks his number is greater because there are more objects.

Do you agree? _____

Talk about it with a partner.

© White Rose Education 2022