Divide a 4-digit number by a 1-digit number

1

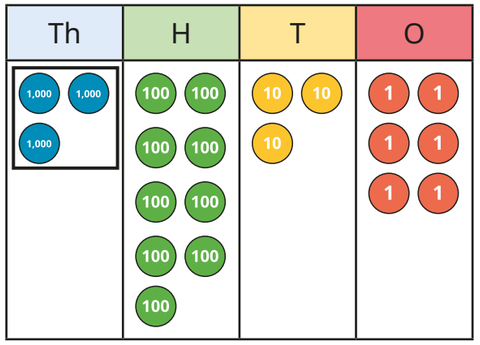

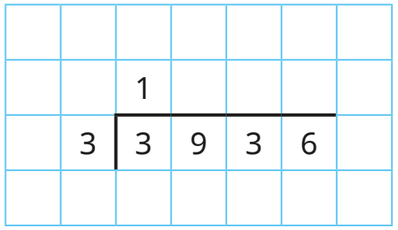

a) Circle the groups of 3 to help you complete the sentences and the division.

The first step has been done for you.

There is 1 group of 3 thousands.

There are ☐ groups of 3 hundreds.

There is ☐ group of 3 tens.

There are ☐ groups of 3 ones.

3,936 ÷ 3 = ☐

b)

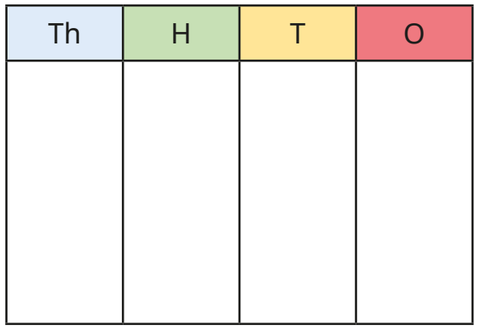

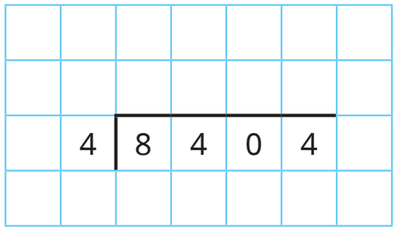

Use the place value chart to work out 8,404 ÷ 4

8,404 ÷ 4 = ☐

2 Use the place value charts to work out the divisions.

a)

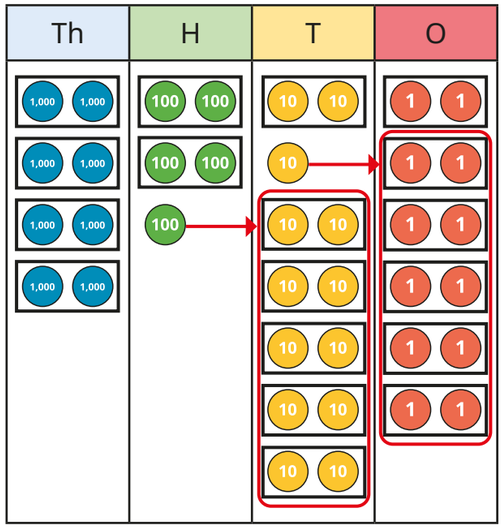

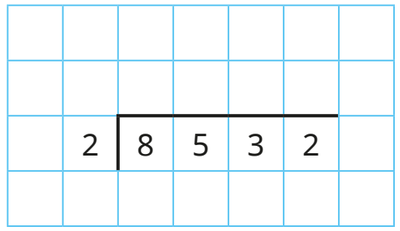

8,532 ÷ 2 = ☐

b)

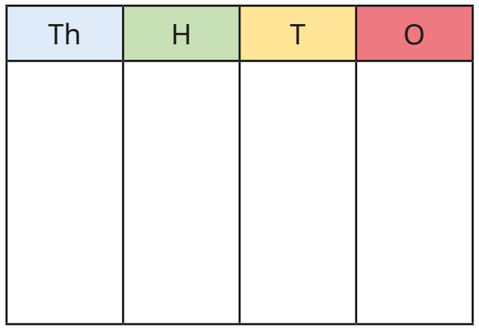

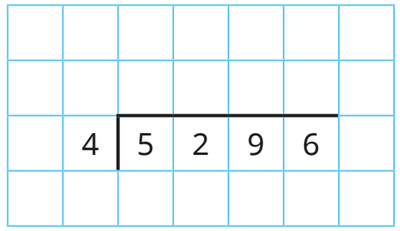

5,296 ÷ 4 = ☐

c)

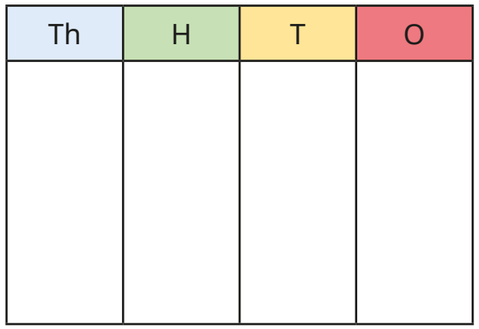

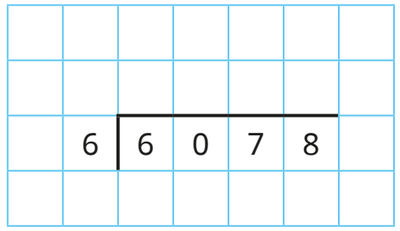

6,078 ÷ 6 = ☐

© White Rose Maths 2022

3 Complete the divisions.

a)

	5	3	5	6	0

b)

	9	2	7	3	6

c)

	4	6	5	2	4

d)

	6	9	7	8	6

e)

	3	4	6	8	3

f)

	1	2	0	7	9

Could you have calculated the answer to part f) more efficiently?

4 Work out the values of a, b and c.

9,415						
a	a	a	a	a	a	a

a = ☐

b	b	b	b	b	b	b	b
5,328							

b = ☐

120		120		120		120	
c	c	c	c	c	c	c	c

c = ☐

5 Fill in the missing digits.

a)

		2	2	☐	1	
	☐	8	9	6	☐	

b)

		3	☐	6	☐	
	☐	6	5	☐	4	

6 Notebooks are available to buy in three different deals.

Deal A	Deal B	Deal C
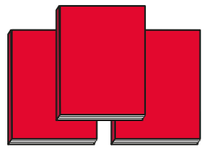	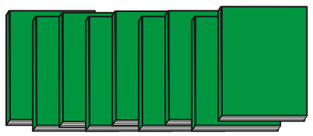	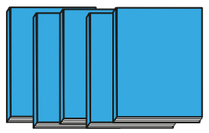
£12.99	£38.16	£25.60

Which is the best deal? _____

Show your workings.

© White Rose Maths 2022