Tens to 100

1 How many apples are there?

a)

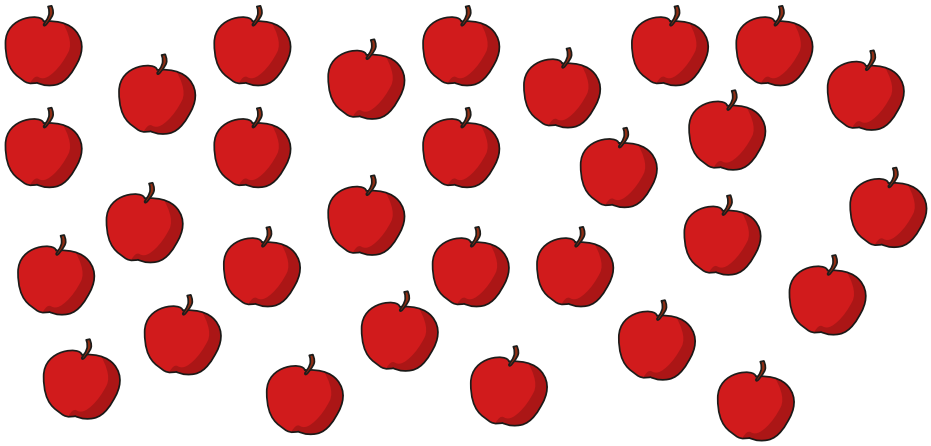

There are ☐ apples.

b)

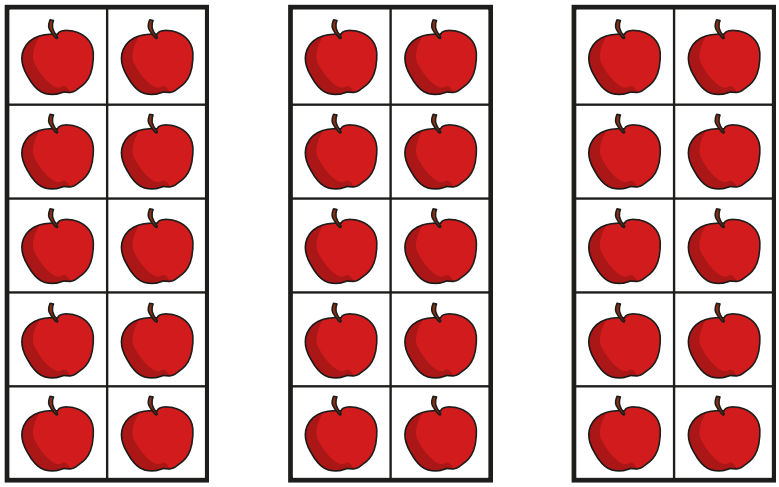

There are ☐ apples.

Which apples are easier to count?

2 Fill in the missing numbers.

The first one has been done for you.

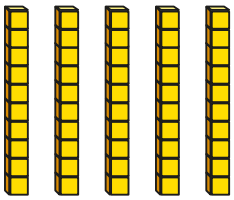

5 tens = 50

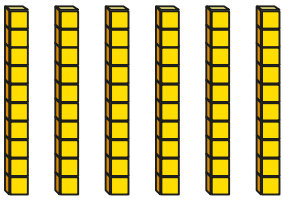

6 tens = ☐

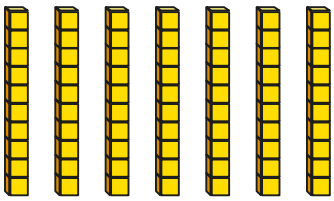

☐ tens = 70

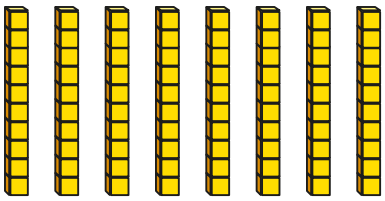

8 tens = ☐

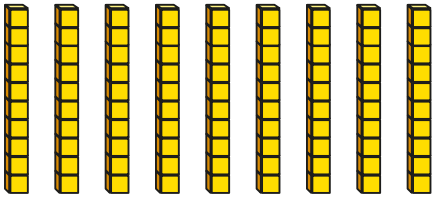

9 tens = ☐

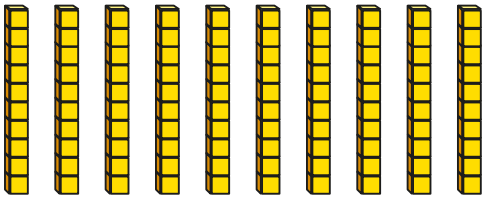

☐ tens = 100

3

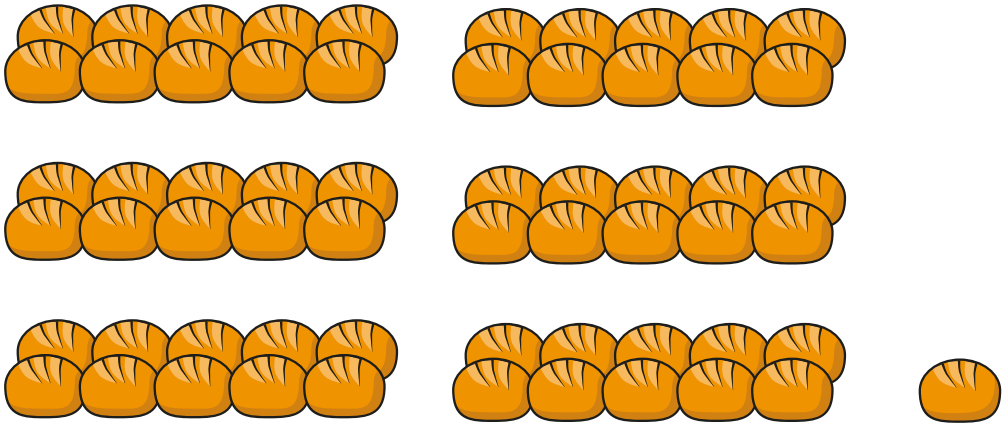

How many bread rolls are there?

There are ☐ bread rolls.

How did you count them?

4

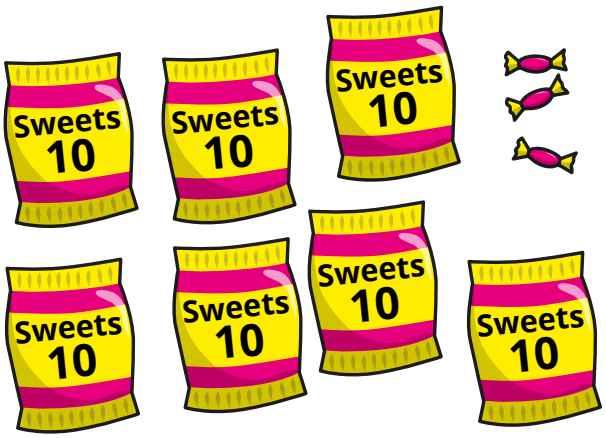

How many sweets are there?

There are ☐ sweets.

How did you count them?

© White Rose Maths 2022