**Y2 – Summer – Block 2 – Step 3 – Tell time past the hour Answers**

| Question | Answer |
|---|---|
| 1 | a) 60<br>b) The small marks on the clock show minutes. |
| 2 | 5 |
| 3 | a) 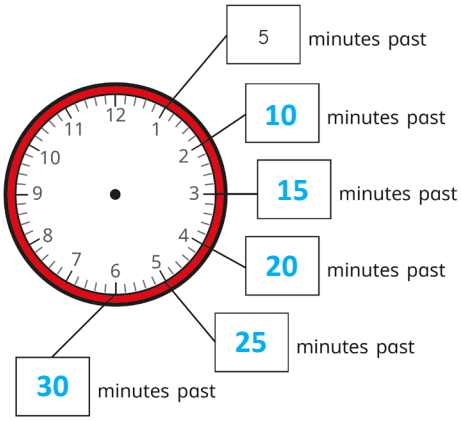 <br>b) quarter past<br>c) half past |
| 4 | a) 20 minutes past 2<br>b) 5 minutes past 4<br>c) 10 minutes past 10<br>d) 25 minutes past 5 |
| 5 | a) 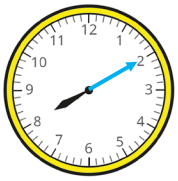 <br>b) 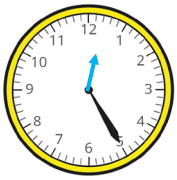 <br>c) 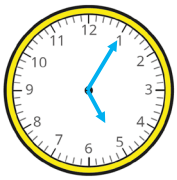 <br>d) 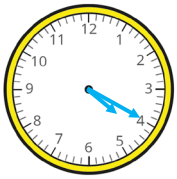 |
| 6 | Tiny has drawn the minute hand pointing to 10 instead of 2 |