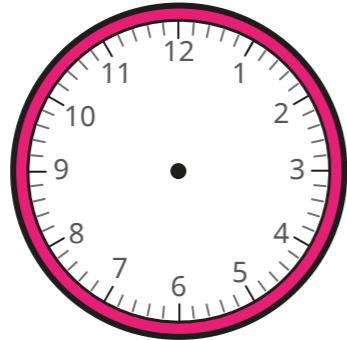


# Tell the time past the hour

1 Here is a clock without a minute or hour hand.





a) How many minutes are there in an hour?

b) How does the clock show the number of minutes in an hour?



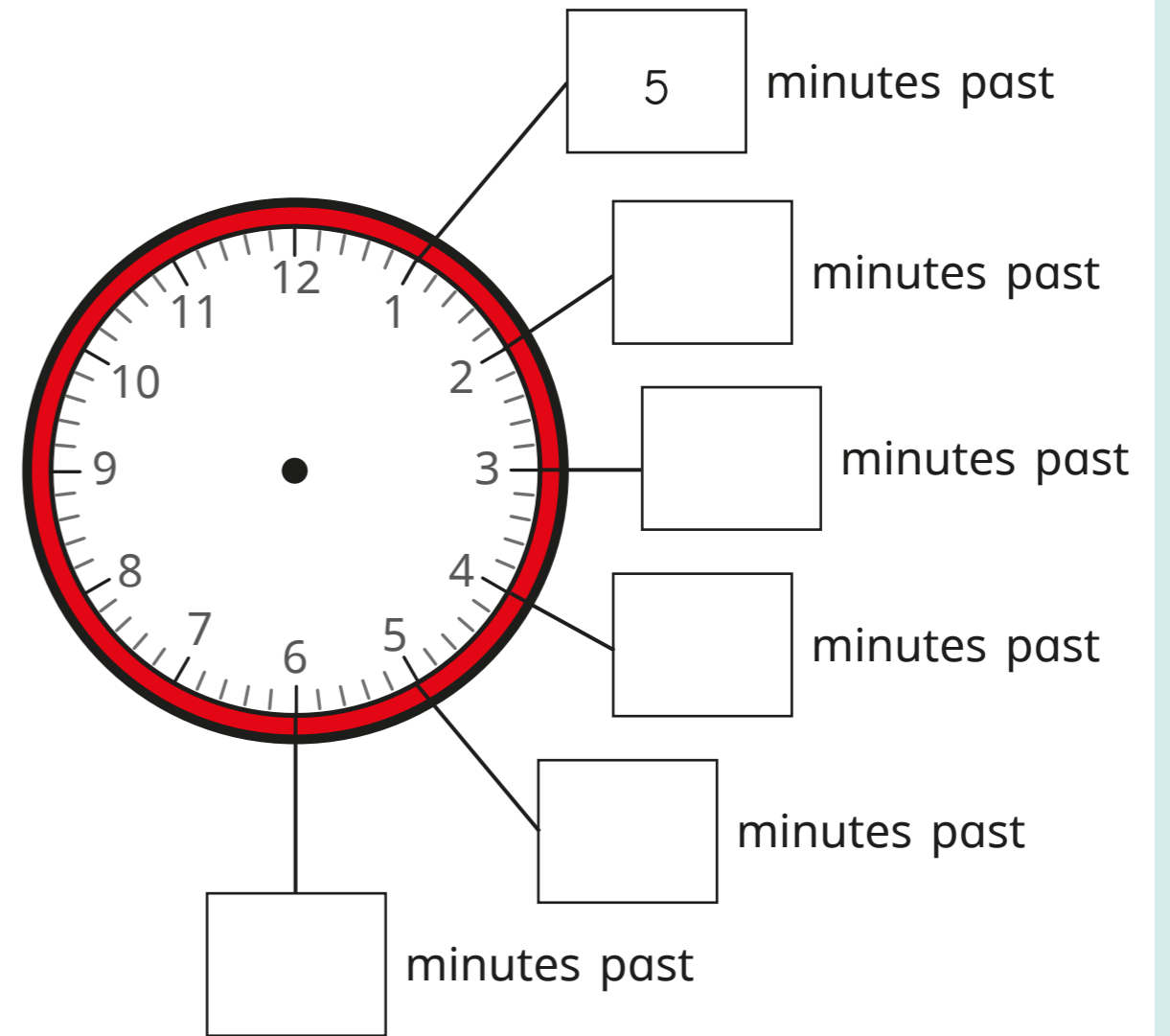
2 The clocks show where the minute hand starts and finishes.



How many minutes have passed?

3 a) What time will it be when the minute hand is pointing to each number?

The first one has been done for you.




b) What is another way of saying "15 minutes past"?


---


c) How else can you write "30 minutes past"?


---

4 Write the times shown on the clocks.


a)   minutes past 2

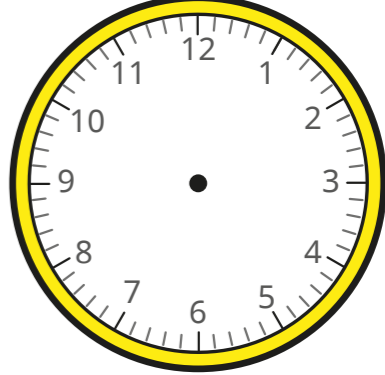
b)   minutes past 4


c)   minutes past

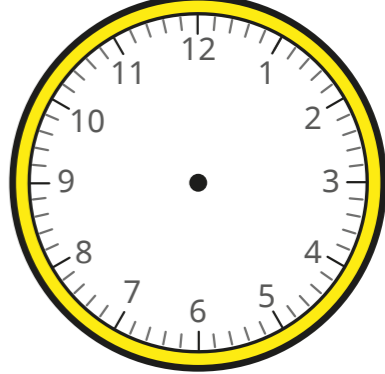
d)   minutes past

5 Draw hands on the clocks to show the times. Some have been started for you.


a)  10 minutes past 8

c)  5 minutes past 5

b)  25 minutes past 12

d)  20 minutes past 4

6 Tiny is trying to show 10 minutes past 3



What mistake has Tiny made?

