Choose notes and coins

1

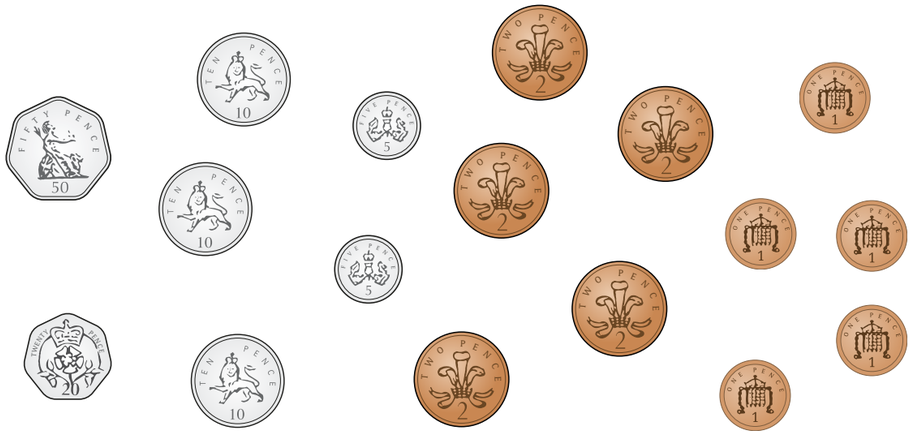

Circle 67p.

Is there another way to do it?

2

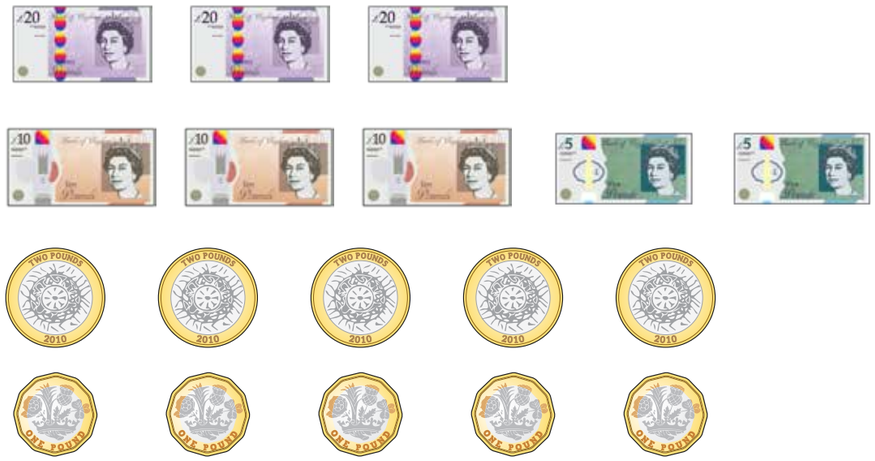

Circle £68

Is there another way to do it?

3

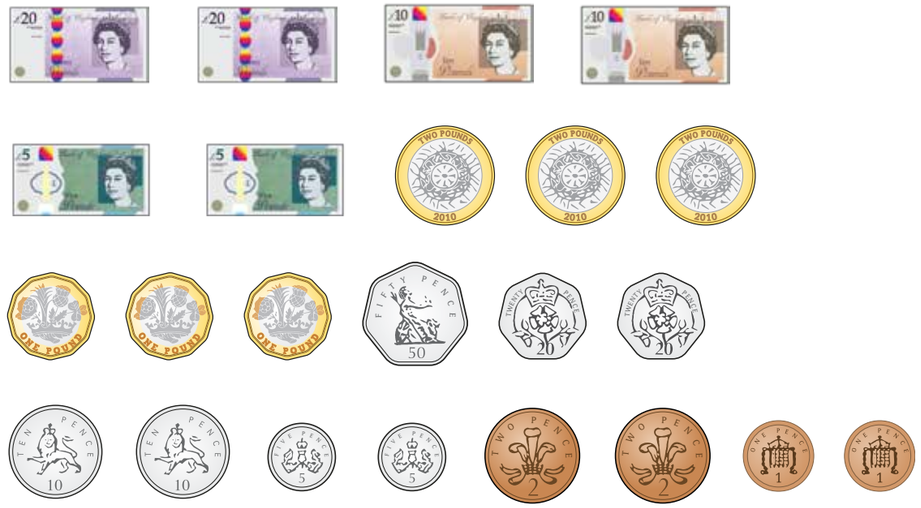

Circle £24 and 37p

4 Which pictures do **not** show £5 and 20p?

Tick your answers.

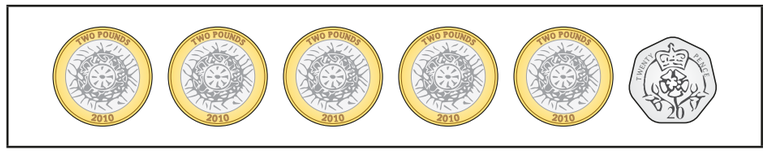

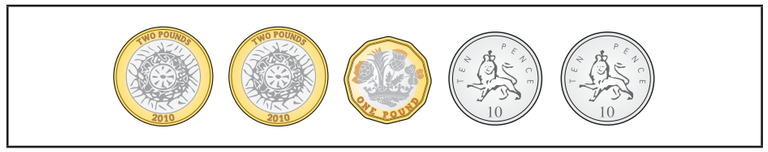

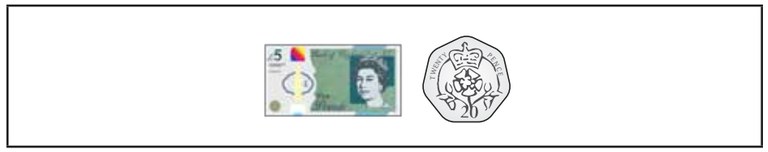

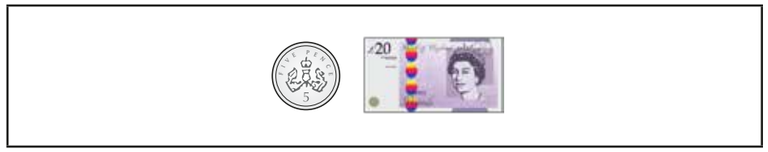

© White Rose Maths 2022

5 Draw coins to show the amounts of money.

a) 52p

b) £16

c) £6 and 23p

Compare answers with a partner.

Are your answers the same?

6 Dan wants to buy this comic book.

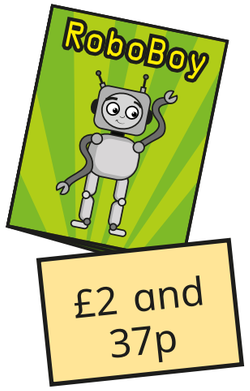

He has this money.

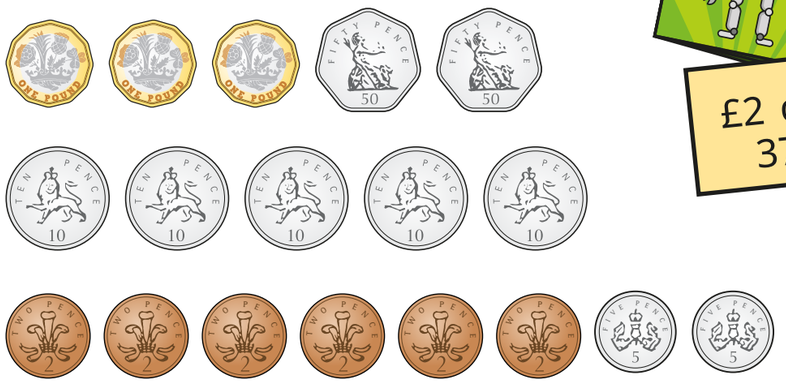

Circle the coins that Dan can use.

Is there another way to do it?

7

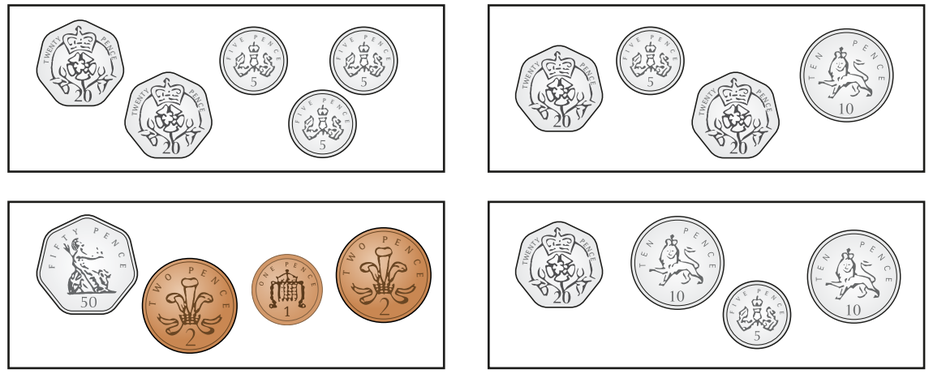

Which set of coins is the odd one out?

Tick your answer.

How did you work this out?

Compare answers with a partner.

© White Rose Maths 2022