Make the same amount

1

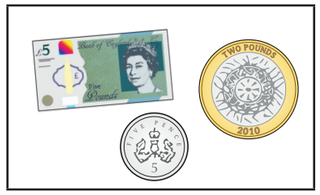

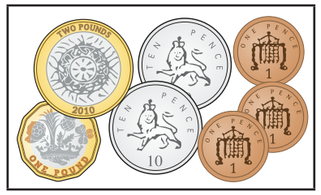

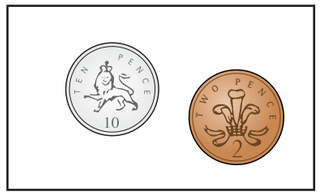

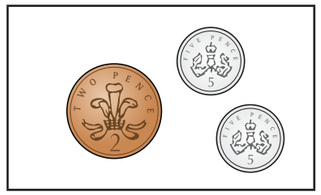

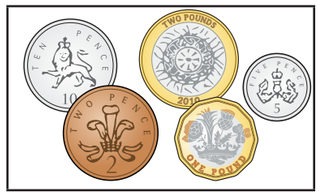

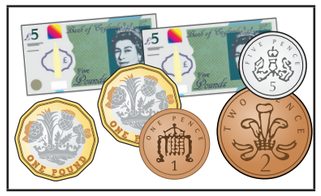

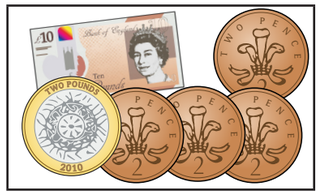

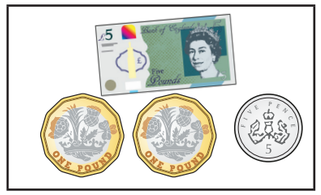

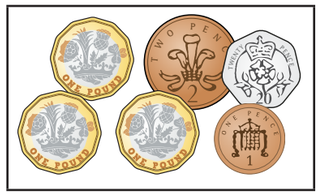

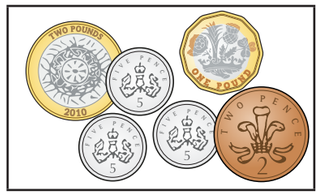

Match the amounts.

2 Rosie is making 70p in different ways.

a)

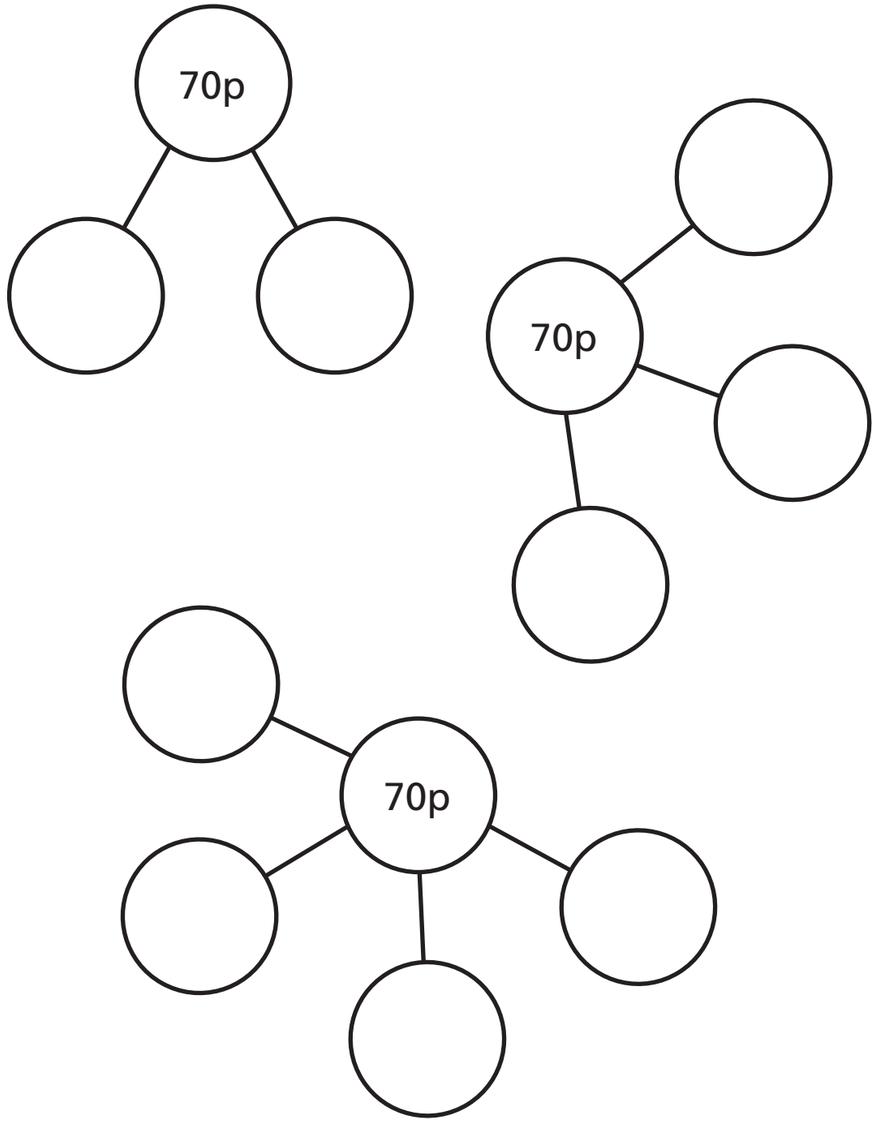

Complete the part-whole models to show the coins Rosie can use.

b) Can you make 70p in any other ways?

Talk about it with a partner.

© White Rose Maths 2019

3

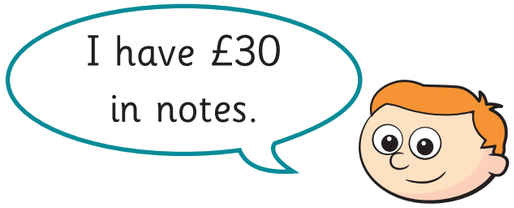

a) What notes could Ron have?

_____

b) What is the fewest number of notes Ron could have?

Which notes are they?

_____

c) What is the greatest number of notes Ron could have?

Which notes are they?

_____

4 Represent £4 and 51p in two different ways.

5 Dexter, Dora and Rosie each have some money.

a)

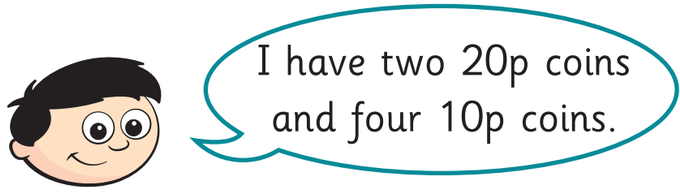

How much money does Dexter have?

b)

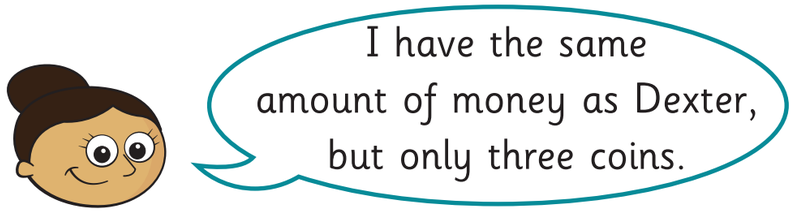

Draw Dora's coins.

c)

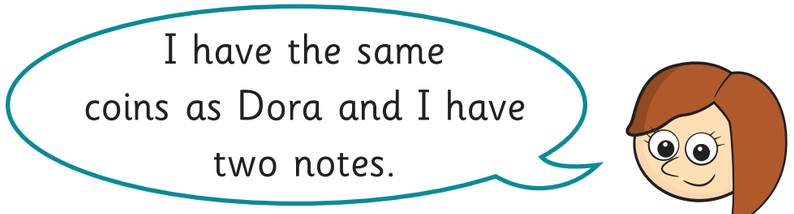

How much money could Rosie have?

£ _____ and _____ p

Compare answers with a partner.

© White Rose Maths 2019