Multiply by 1 and 0

1

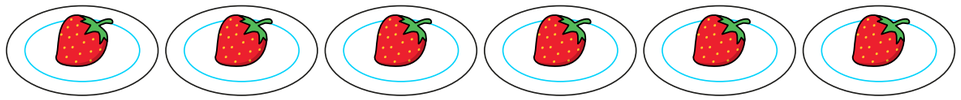

Write a multiplication to work out the total number of strawberries.

6 × 1 = 6

2

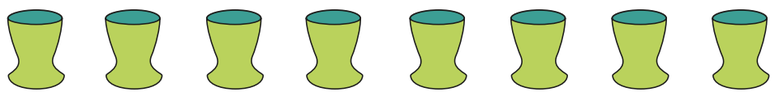

a) How many flowers are in each vase? 0

b) How many flowers are there in total?

Complete the calculation.

8 × 0 = 0

3

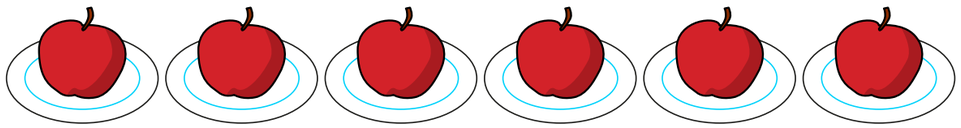

Circle the calculation that works out the number of apples.

6 × 0 6 × 1 6 × 2

4

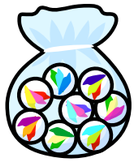

How many marbles are there in total?

1 × 8 = 8

5 Complete the calculations.

a) 3 × 1 = 3

b) 1 × 3 = 3

c) 7 × 1 = 7

d) 7 × 0 = 0

e) 1 × 4 = 4

f) 1 × 14 = 14

g) 12 × 0 = 0

i) 1 × 31 = 31

6 What could the missing number be?

0 × ☐ = 0

Explain how you know.

Anything. Any number multiplied by 0 is equal to 0

© White Rose Maths 2019

7 **a)** Circle all the calculations that have an answer of zero.

39 × 1 95 × 0 178 × 0

4 × 1 0 × 16

8 × 0 0 × 0 42 × 1

b) How did you work out which calculations to circle?

There was a 0 in the calculation.

8 Eva and Mo are working out some multiplication problems.

a)

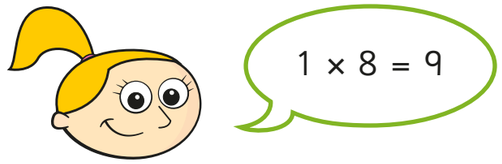

What mistake has Eva made?

She has added 1 and 8

b)

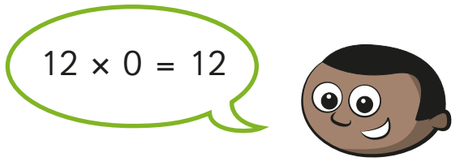

What mistake has Mo made?

He has multiplied 12 by 1 not 0

Talk about your answers with a partner.

9 Work out these multiplications.

a) 2 × 1 = 2

1 × 4 = 4

2 × 4 × 1 = 8

b) 8 × 1 = 8

8 × 1 × 2 = 16

8 × 1 × 3 = 24

What pattern do you notice in each part?

Talk about it with a partner.

c) What multiplication would come next in part b)?

8 × 1 × 4 = 32

10

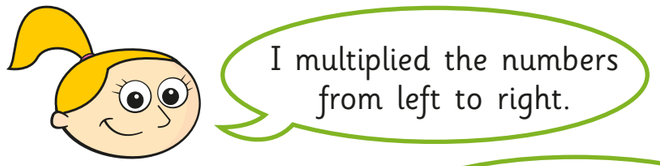

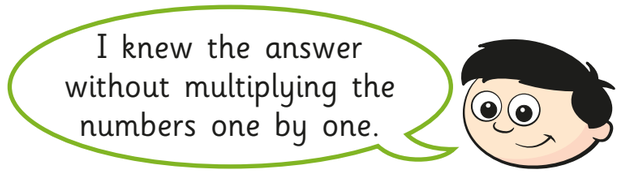

Eva and Dexter have 6 digit cards.

They multiply them all together.

3	4	0	9	1	2

What could Dexter's method be?

Talk about it with a partner.

© White Rose Maths 2019