Comparing numbers (1)

1 Which is the greater number in each pair?

Tick your answers.

a)

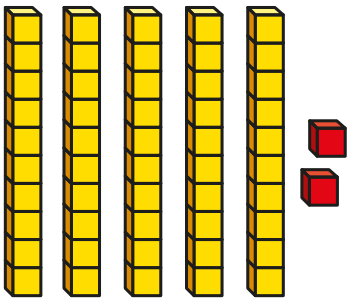

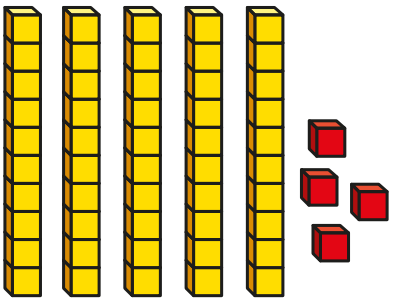

b)

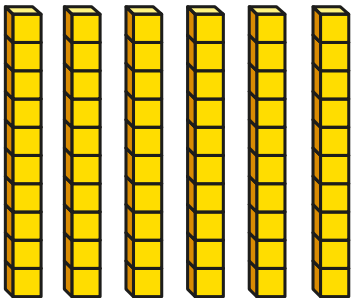

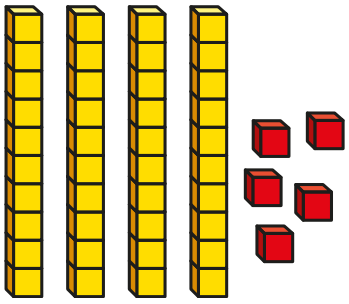

c)

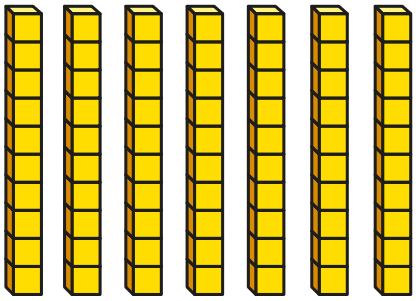

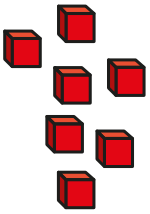

How do you know?

2

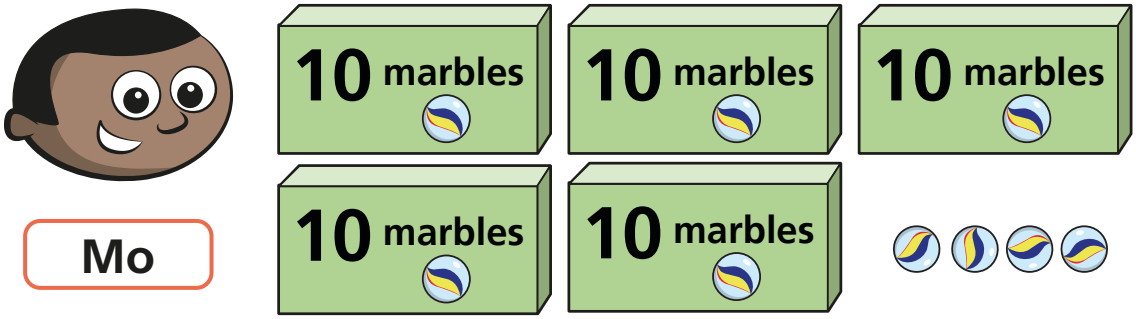

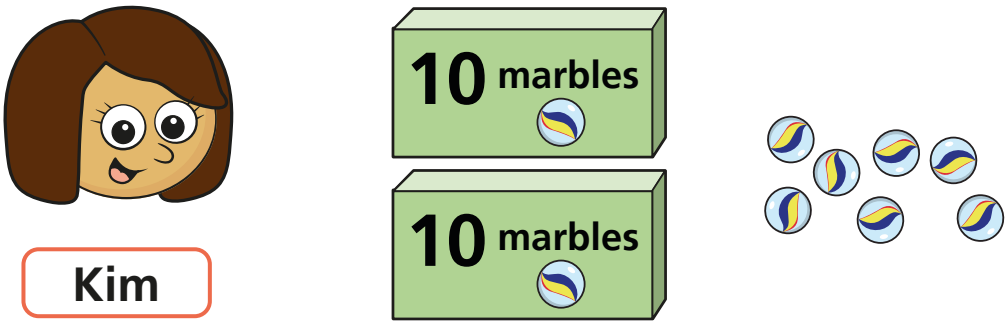

Mo and Kim each have some marbles.

a) How many marbles does Mo have? ☐

b) How many marbles does Kim have? ☐

c) Who has more marbles? _____

How do you know?

3 Use base 10

a) Make a number greater than 50

What number did you make? ☐

b) Make a number less than 90

What number did you make? ☐

c) Make a number greater than 80 but less than 100

What number did you make? ☐

Talk about your answers.

4 Write **greater than** or **less than** to complete the sentences.

a) 72 is _____ 83

b) 100 is _____ 99

c) 65 is _____ 56

© White Rose Maths 2020