Subtract Tens from 3 Digits

1. Solve the subtraction calculation:

839 – 60

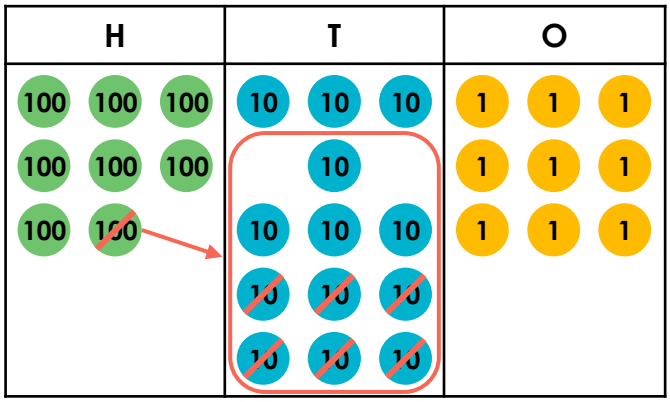

VF

2.

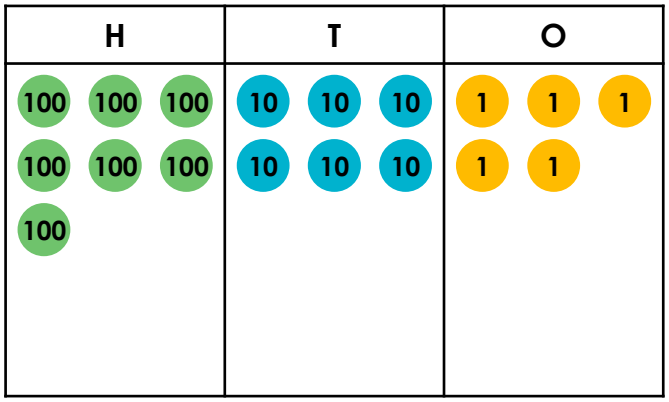

A rugby team had 765 fans. They lost 90 after a bad defeat. Use the place value grid to find how many fans were left.

VF

3.

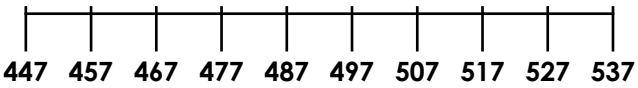

Match the subtraction number sentences to their answers. Use the number line to help you.

A. 517 – 40 **457**

B. 537 – 70 **467**

C. 507 – 50 **477**

VF

4. Cora is calculating the following subtraction: 628 – 80.

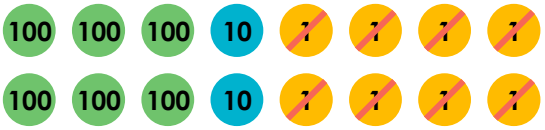

She says,

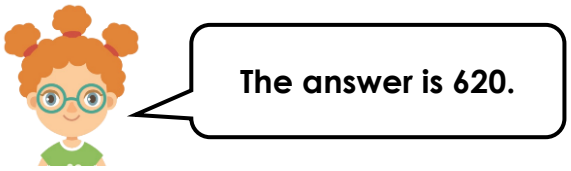

Is she correct? Explain your reasoning.

R

5.

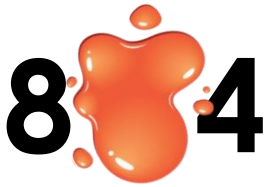

I subtracted a 2-digit number from 944.

My answer is:

What number did I subtract?

Give three possible answers.

PS

6. Which subtraction is the odd one out? Prove it.

A. 223 – 30

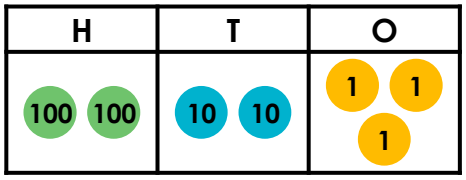

B. 233 – 50

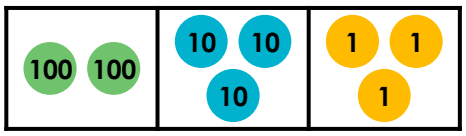

C. 213 – 20

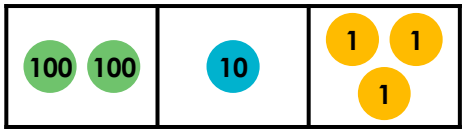

R