# Subtraction – not crossing 10

**1** Cross out counters to work out the subtractions.

**a)**

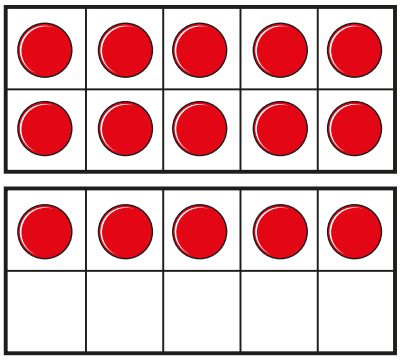

15 – 4 = ☐

**b)**

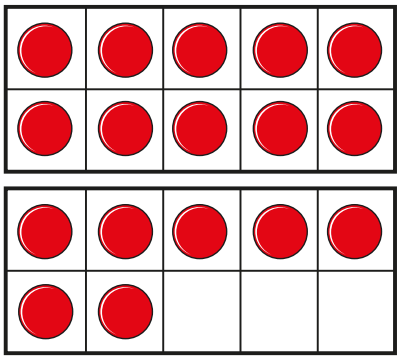

17 – 5 = ☐

**c)**

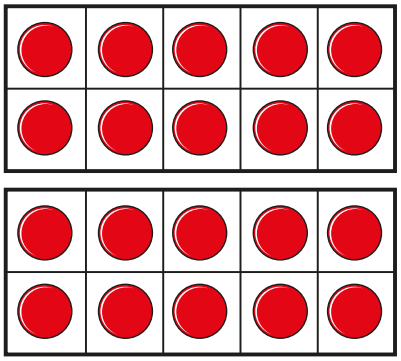

☐ = 20 – 3

**2**

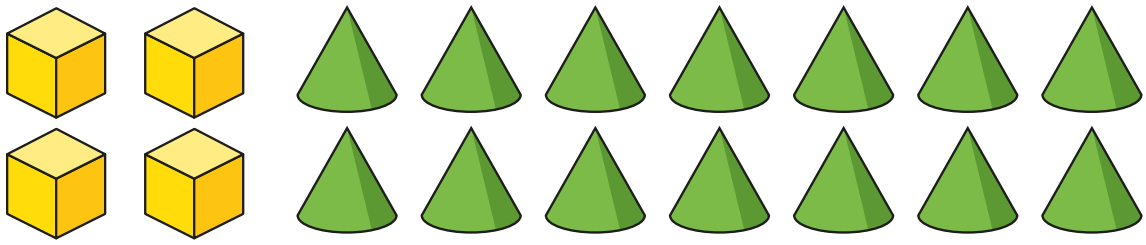

Teddy has these shapes.

He gives Eva 3 cones.

How many cones does Teddy have left?

☐ – ☐ = ☐

Teddy has ☐ cones left.

**3** Complete the subtractions.

**a)** 13 – 2 = ☐

**c)** 15 – 4 = ☐

**b)** 14 – 3 = ☐

**d)** 16 – 5 = ☐

What do you notice?

Use this to fill in the missing numbers.

17 – ☐ = 11

19 – ☐ = 11

© White Rose Maths 2019