Counting in 2s

Count in 2s and fill in the missing numbers on the socks.

2			
	12		16
		22	
26			
		38	
42			

twinkl.com

visit twinkl.com