Divide by 10

1

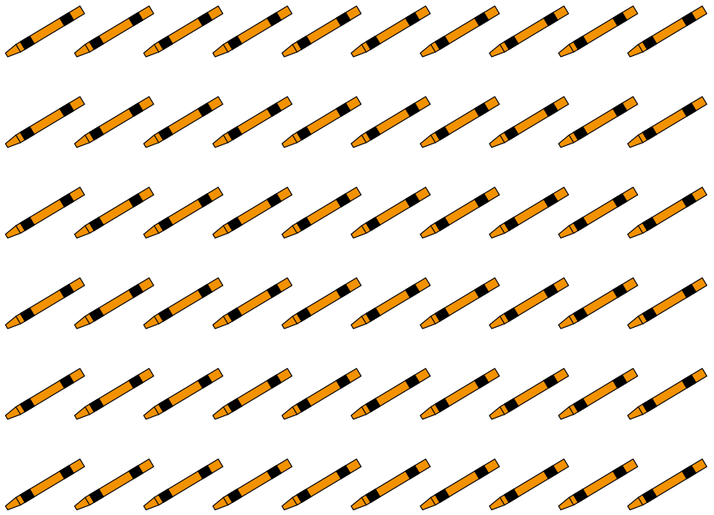

Here are some crayons.

A pack holds 10 crayons.

How many packs can be made?

Complete the sentences.

There are ☐ crayons.

There are ☐ crayons in a pack.

60 ÷ 10 = ☐

☐ packs can be made.

2

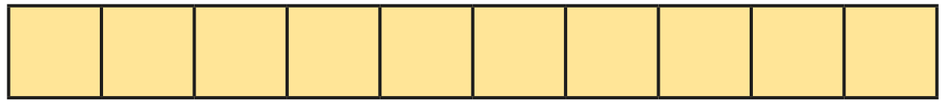

Share 40 counters equally between 10 groups.

Complete the division.

40 ÷ ☐ = ☐

3

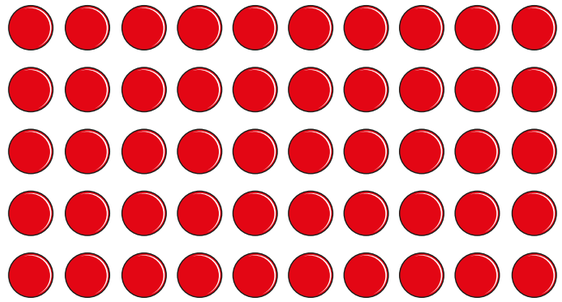

Use the array to complete the fact family.

☐ × ☐ = ☐

☐ × ☐ = ☐

☐ ÷ ☐ = ☐

☐ ÷ ☐ = ☐

© White Rose Maths 2019

4 Write the missing numbers.

a) 70 ÷ 10 = ☐

b) 80 ÷ 10 = ☐

c) 1 ten ÷ 10 = ☐

d) ☐ tens ÷ 10 = 2

e) ☐ ÷ 10 = 6

5 Rosie has these number cards.

4	10	40

Complete the number sentences using only these numbers.

☐ ÷ ☐ = ☐

☐ × ☐ = ☐

Are there any other ways to complete the sentences?

6 Tommy has 100 stickers for his sticker book.

He can fit 10 stickers on each page.

How many pages can Tommy fill?

☐ ÷ ☐ = ☐

Tommy can fill ☐ pages.

7

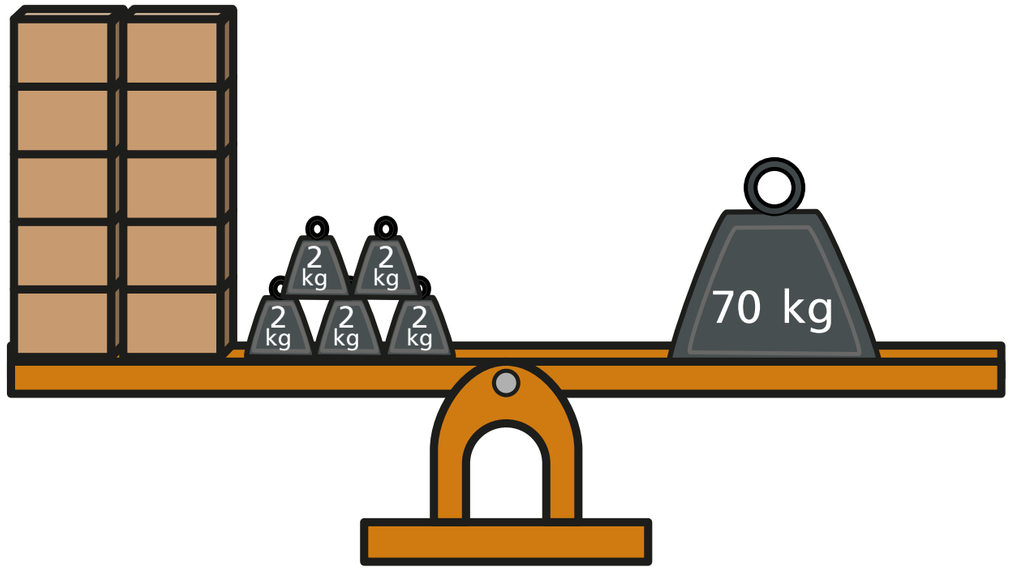

What is the mass of one of the boxes?

☐

© White Rose Maths 2019