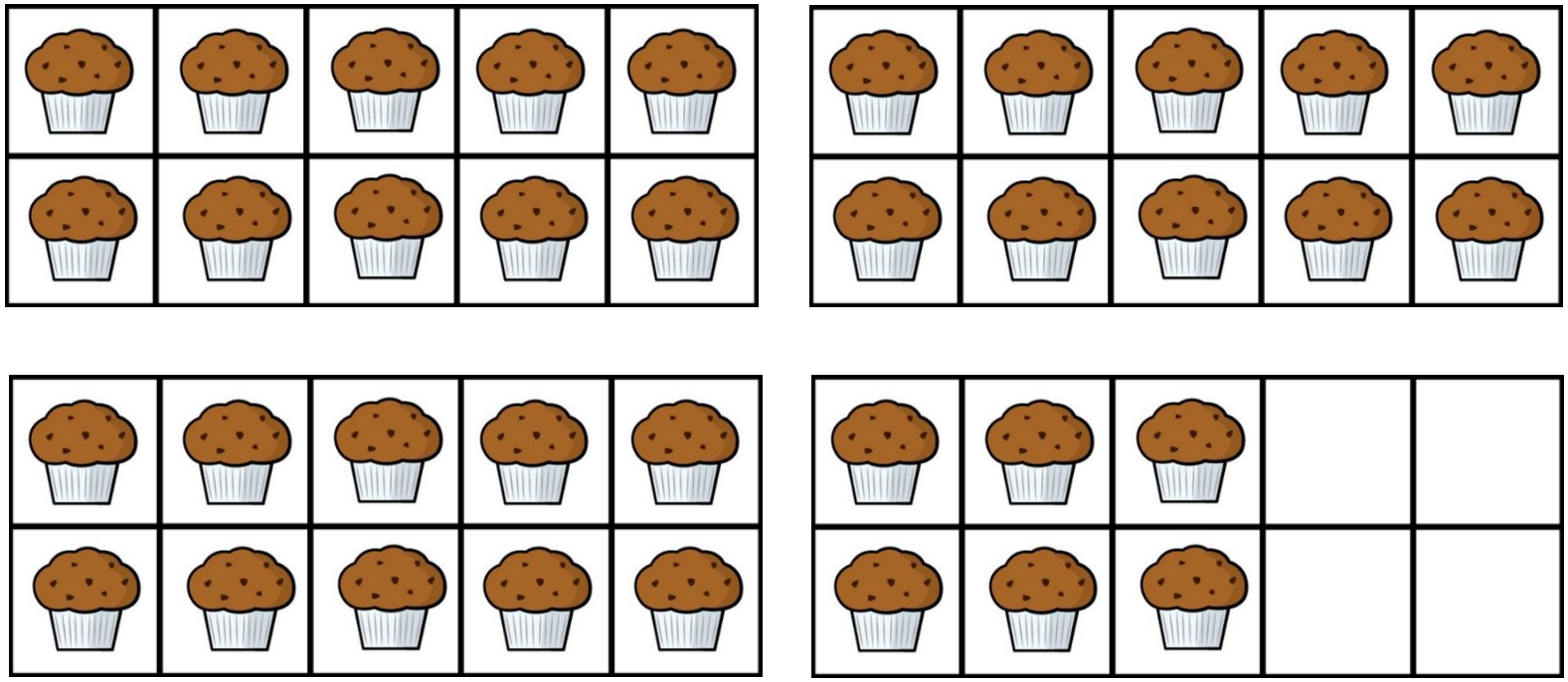

How many cakes are there?

There are ___ cakes.

Complete each number track.

78	79					

45	44	43	42			

Complete the part-whole models.

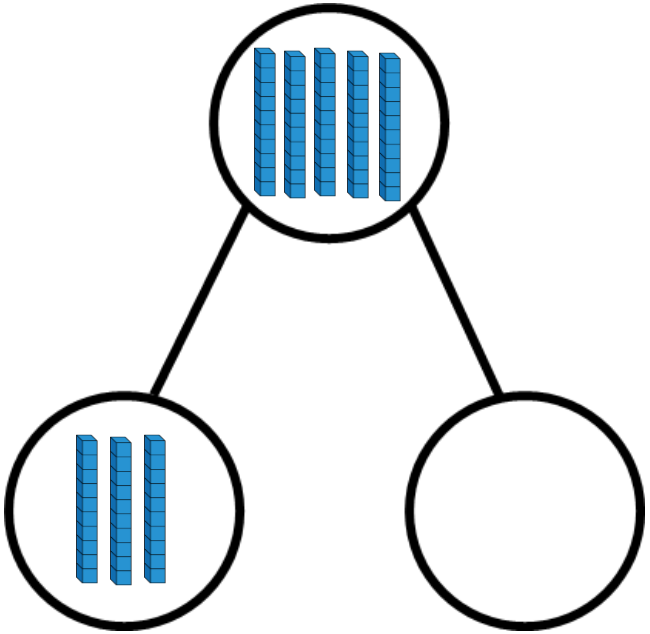

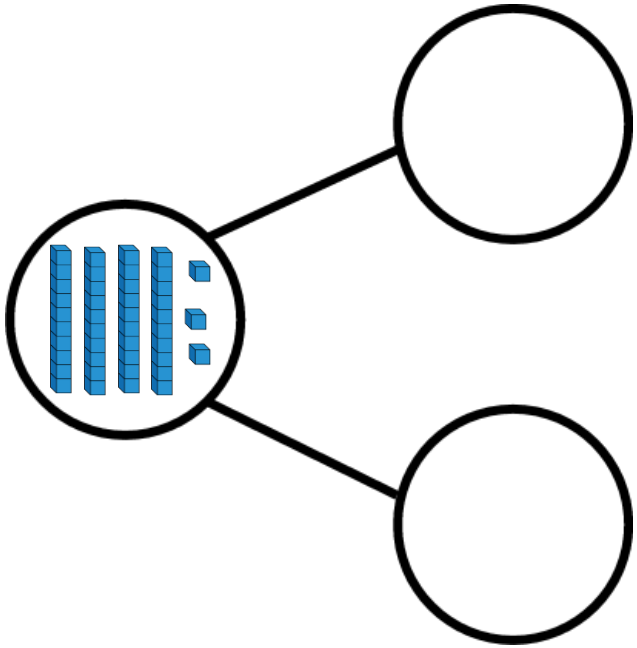

Teddy makes this number.

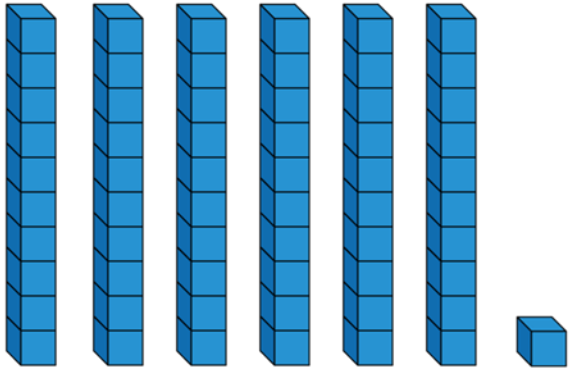

Rosie makes this number.

Tens	Ones
●	● ● ● ● ● ●

Tick the correct statement.

Teddy made the biggest number.	☐
Rosie made the biggest number.	☐
Teddy and Rosie made the same number.	☐

Complete the sentences.

less than	greater than	equal to

7 tens is _____ 69

47 is _____ 48

3 tens and 6 ones is _____ thirty-six

Compare the numbers using <, > or =

9 ◯ 90

51 ◯ 49

Write the numbers in order starting with the smallest.

50 15 75 49

____ ____ ____ ____

Tick the image that shows one more than 31

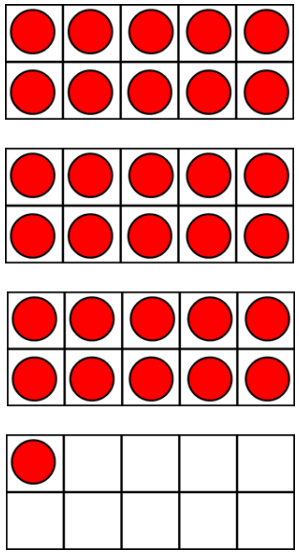

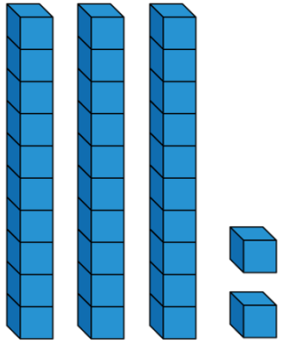

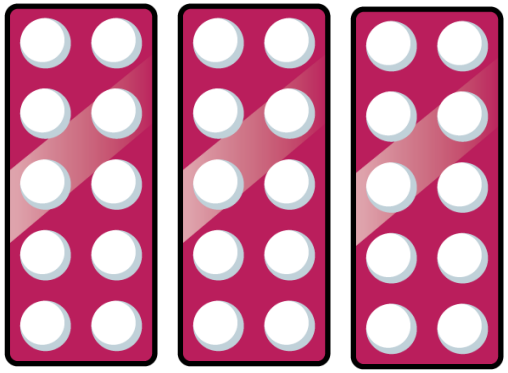

☐ ☐ ☐

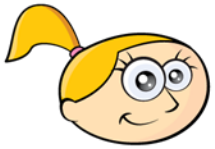

Eva says,

The missing number is greater than 57

$$64 > \_\_\_\_$$

What could the missing number be?